Reflecting in a Mirror Line

Challenge Cards

Reflecting in a Mirror Line

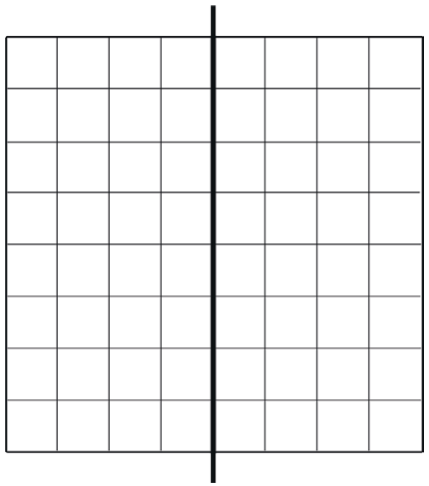

Draw and reflect a quadrilateral.

twinkl.com

Reflecting in a Mirror Line

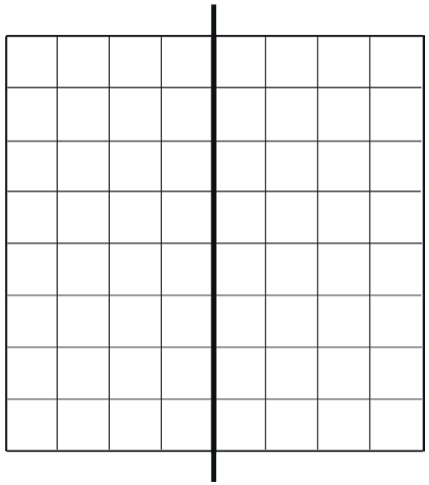

Draw and reflect a right-angled triangle.

twinkl.com

Reflecting in a Mirror Line

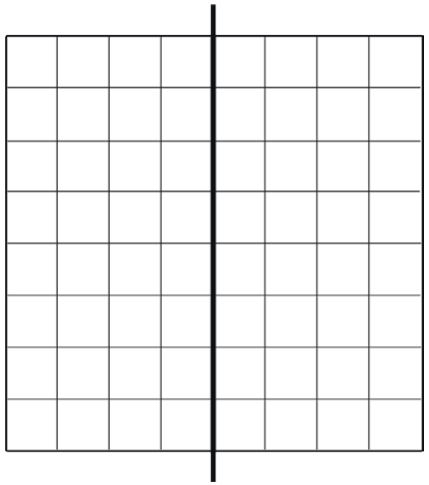

Draw and reflect a shape with 2 right angles.

twinkl.com

Reflecting in a Mirror Line ★

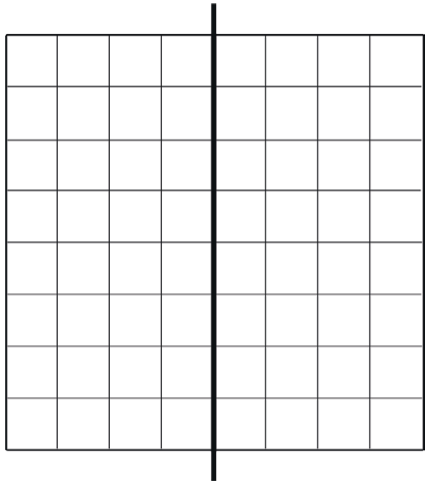

Draw and reflect a shape with one set of parallel lines.

twinkl.com

Reflecting in a Mirror Line ★

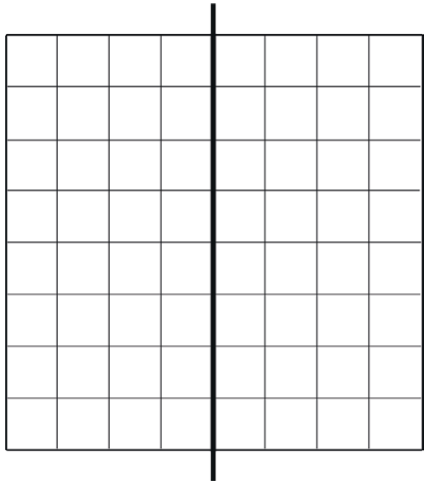

Draw and reflect a pentagon.

twinkl.com

Reflecting in a Mirror Line ★

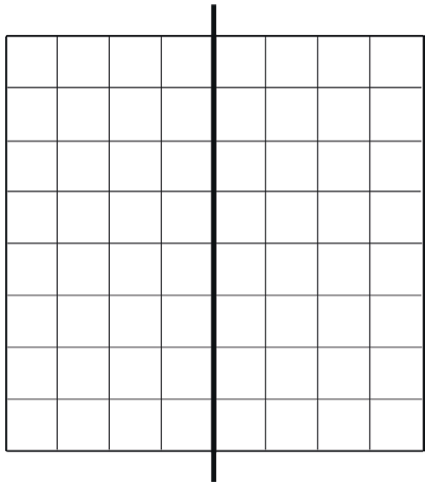

Draw and reflect an isosceles triangle.

twinkl.com

Reflecting in a Mirror Line ★★

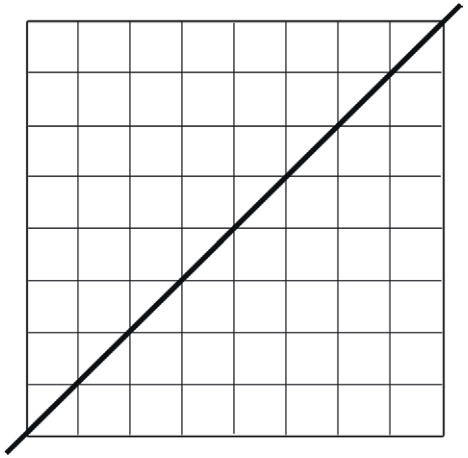

Draw and reflect a quadrilateral.

twinkl.com

Reflecting in a Mirror Line

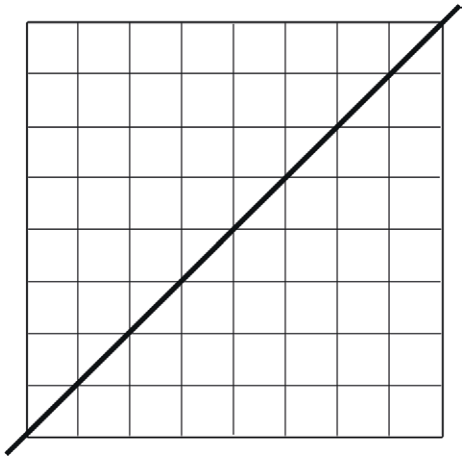

Draw and reflect a right-angled triangle.

twinkl.com

Reflecting in a Mirror Line

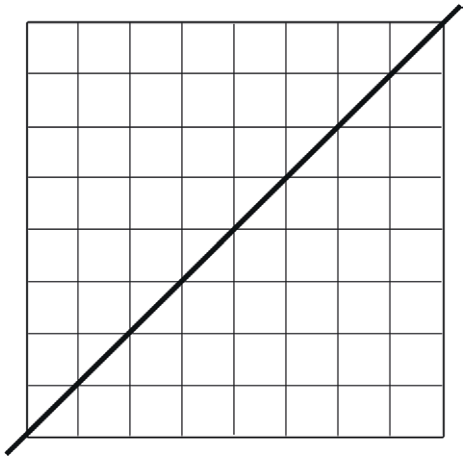

Draw and reflect a shape with 2 right angles.

twinkl.com

Reflecting in a Mirror Line

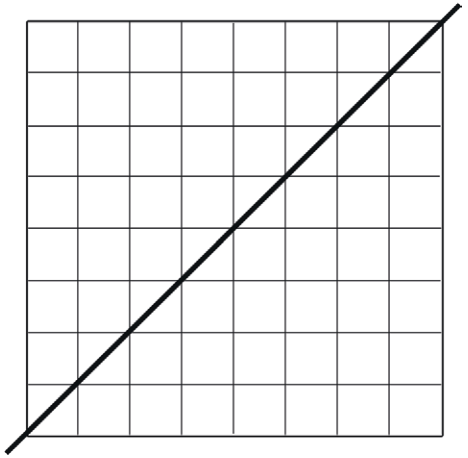

Draw and reflect a shape with one set of parallel lines.

twinkl.com

Reflecting in a Mirror Line

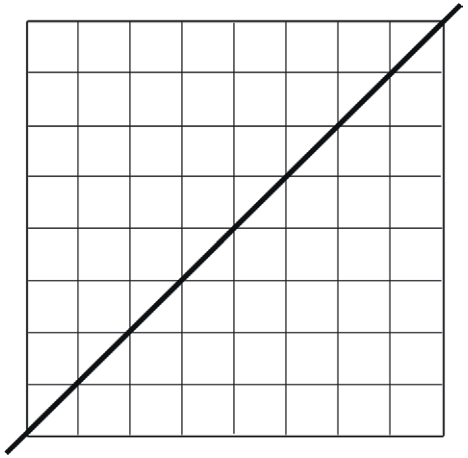

Draw and reflect a pentagon.

twinkl.com

Reflecting in a Mirror Line

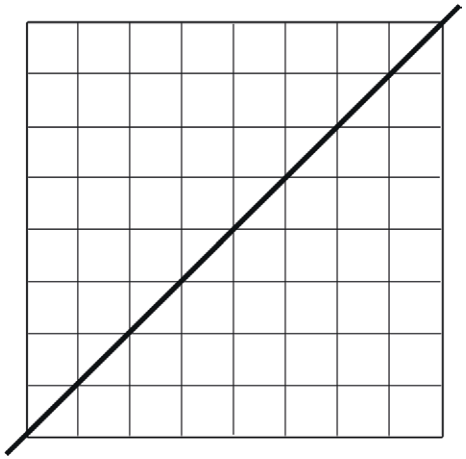

Draw and reflect an isosceles triangle.

twinkl.com

Reflecting in a Mirror Line

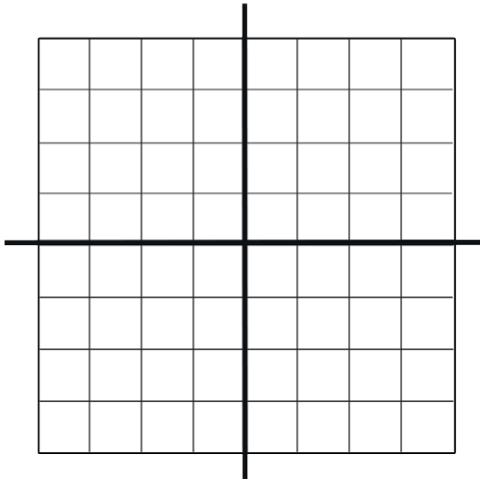

Draw and reflect a quadrilateral in all 4 quadrants.

twinkl.com

Reflecting in a Mirror Line

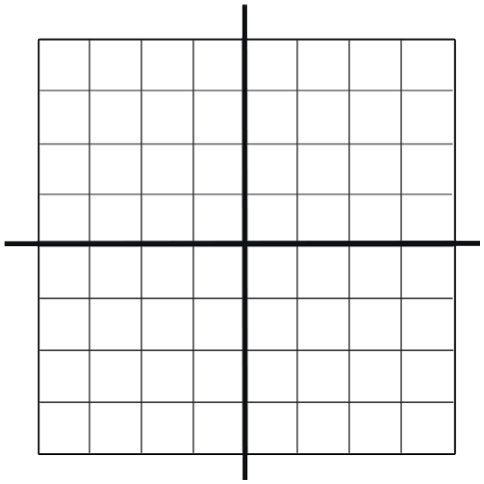

Draw and reflect a right-angled triangle in all 4 quadrants.

twinkl.com

Reflecting in a Mirror Line

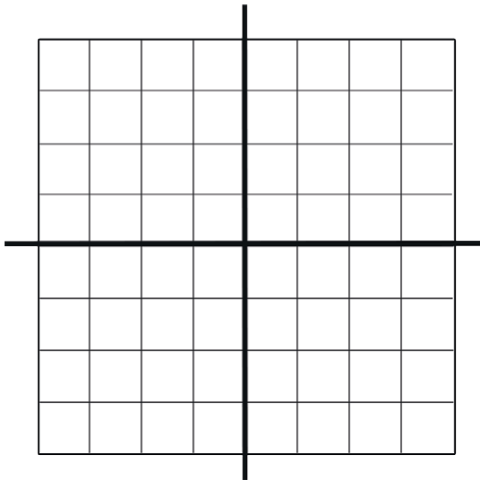

Draw and reflect a shape with 2 right angles in all 4 quadrants.

twinkl.com

Reflecting in a Mirror Line

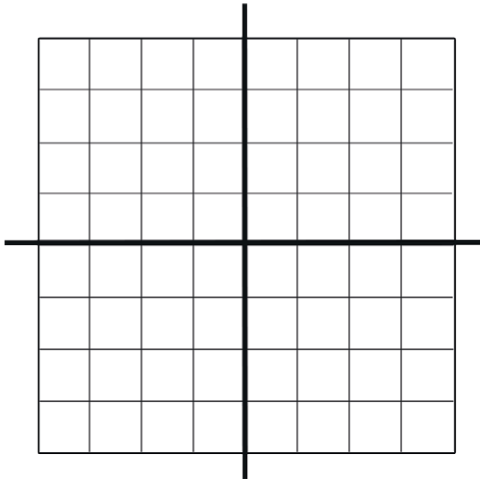

Draw and reflect a shape with one set of parallel lines in all 4 quadrants.

twinkl.com

Reflecting in a Mirror Line

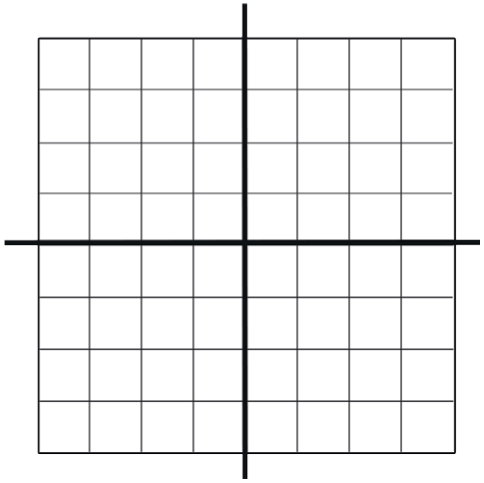

Draw and reflect a pentagon in all 4 quadrants.

twinkl.com

Reflecting in a Mirror Line

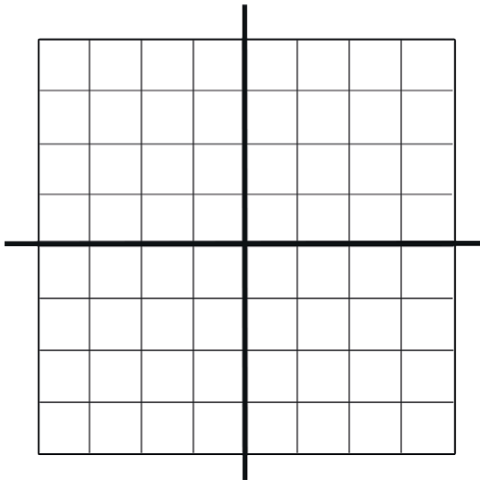

Draw and reflect an isosceles triangle in all 4 quadrants.

twinkl.com