Café Coordinates

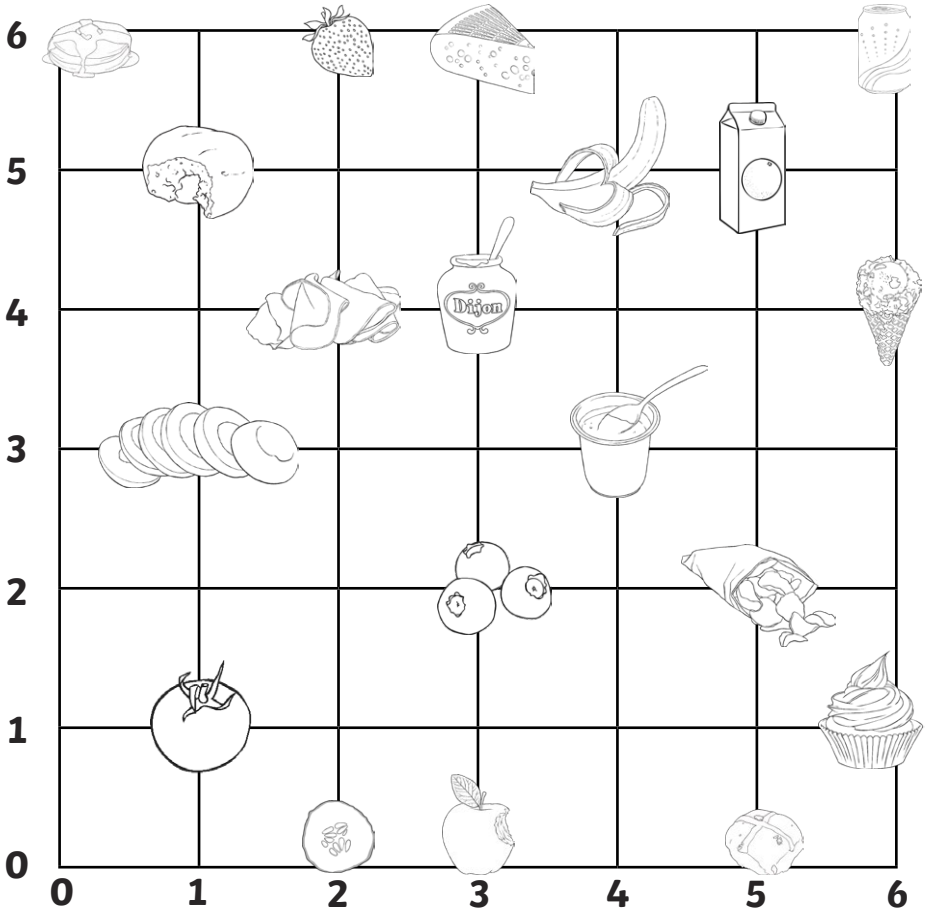

To read coordinates in the first quadrant.

What food and drink is at the following coordinates?

(3,2) = _____

(6,1) = _____

(2,6) = _____

(1,3) = _____

(4,3) = _____

(2,0) = _____

(3,6) = _____

(1,5) = _____

(5,2) = _____

(6,6) = _____

pancakes	strawberry	cheese	cola
doughnut	banana	orange juice	ham
mustard	ice cream	eggs	yoghurt
blueberries	tomato	cupcake	cucumber
apple	hot cross bun	crisps	

Café Coordinates

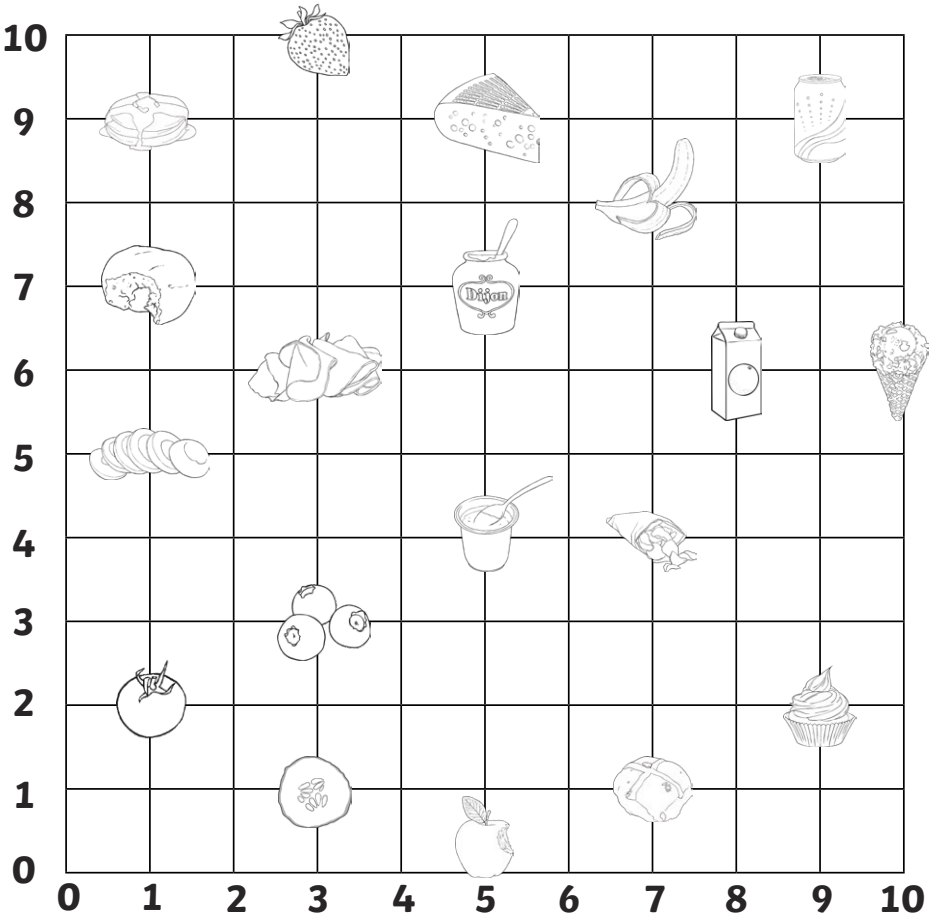

To read coordinates in the first quadrant.

What food and drink is at the following coordinates?

(1,9) = _____

(1,5) = _____

(10,6) = _____

(9,9) = _____

(5,4) = _____

(7,4) = _____

(9,2) = _____

(3,10) = _____

(5,9) = _____

(7,1) = _____

pancakes	strawberry	cheese	cola
doughnut	banana	orange juice	ham
mustard	ice cream	eggs	yoghurt
blueberries	tomato	cupcake	cucumber
apple	hot cross bun	crisps	

Café Coordinates

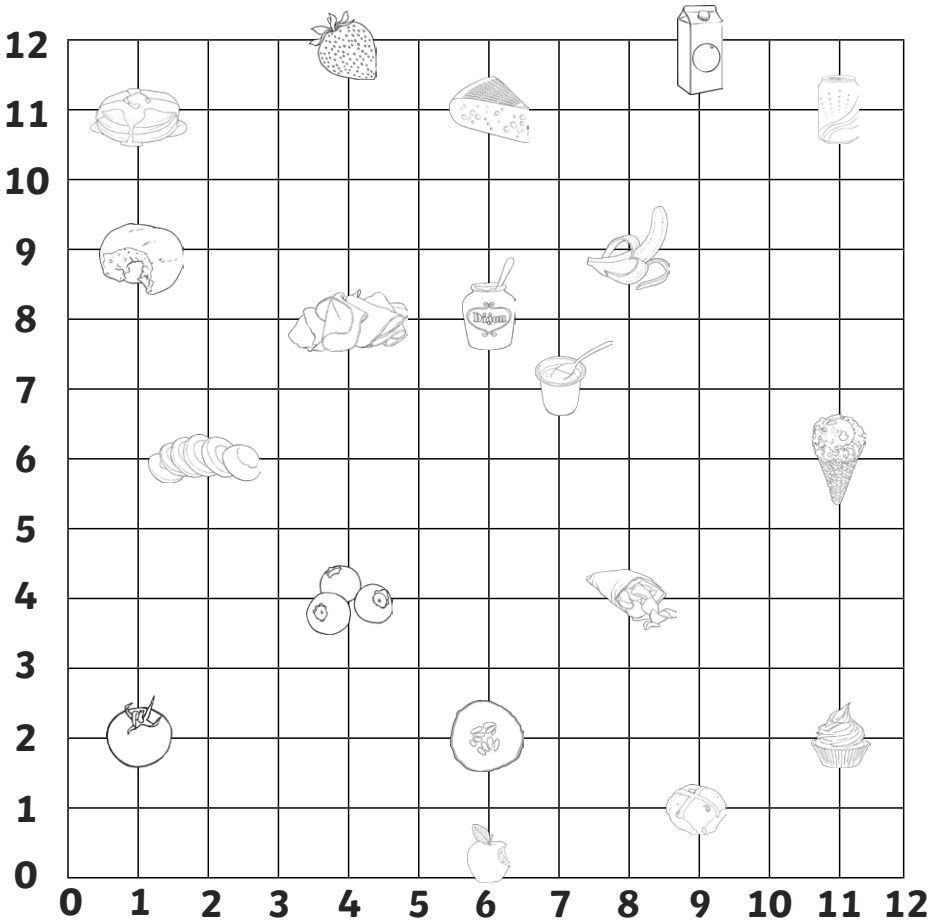

To read coordinates in the first quadrant.

What food and drink is at the following coordinates?

(6,11) = _____

(7,7) = _____

(2,6) = _____

(11,6) = _____

(11,11) = _____

(1,9) = _____

(9,1) = _____

(8,4) = _____

(4,8) = _____

(6,2) = _____

pancakes	strawberry	cheese	cola
doughnut	banana	orange juice	ham
mustard	ice cream	eggs	yoghurt
blueberries	tomato	cupcake	cucumber
apple	hot cross bun	crisps	

Café Coordinates - **Answers**

★

(3,2) = blueberries

(6,1) = cupcake

(2,6) = strawberry

(1,3) = eggs

(4,3) = yoghurt

(2,0) = cucumber

(3,6) = cheese

(1,5) = doughnut

(5,2) = crisps

(6,6) = cola

★★

(1,9) = pancakes

(10,6) = ice cream

(5,4) = yoghurt

(9,2) = cupcake

(5,9) = cheese

(1,5) = eggs

(9,9) = cola

(7,4) = crisps

(3,10) = strawberry

(7,1) = hot cross bun

★★★

(6,11) = cheese

(2,6) = eggs

(11,11) = cola

(9,1) = hot cross bun

(4,8) = ham

(7,7) = yoghurt

(11,6) = ice cream

(1,9) = doughnut

(8,4) = crisps

(6,2) = cucumber