Missing Money

To solve missing money problems.

Can you make each column and row add up to the correct amount?

Place 1p, 2p and 5p coins into the empty boxes to help you solve the problem.

	9p	9p	7p	12p
9p	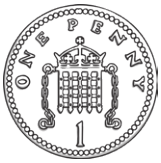	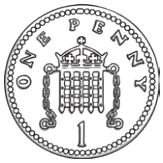		
6p	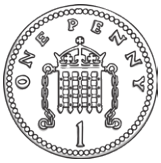		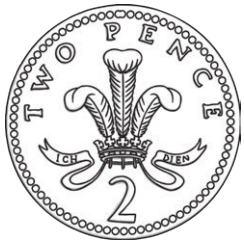	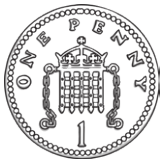
14p	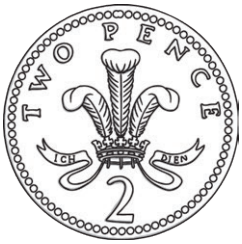	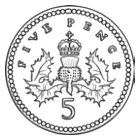		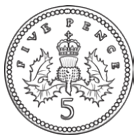
8p		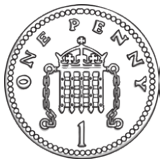		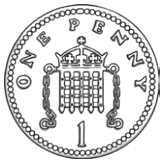

Draw the missing coins when you have found the solution.

Missing Money **Answers**

Can you make each column and row add up to the correct amount?

Place 1p, 2p and 5p coins into the empty boxes to help you solve the problem.

	9p	**9p**	**7p**	**12p**
9p	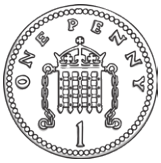	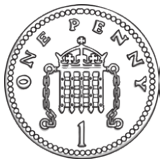	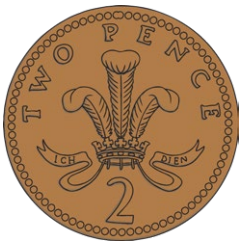	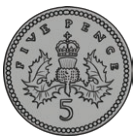
6p	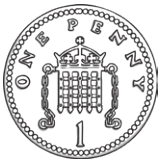	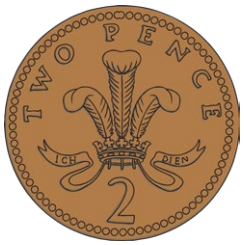	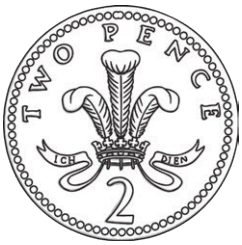	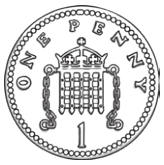
14p	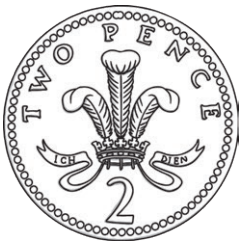	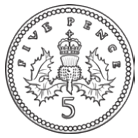	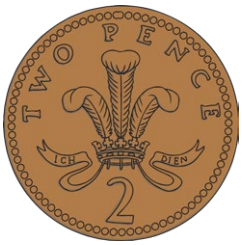	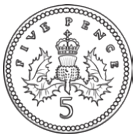
8p	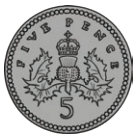	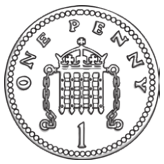	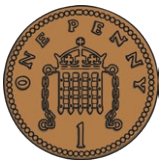	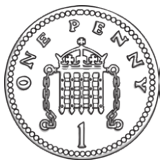

Draw the missing coins when you have found the solution.

Missing Money

To solve missing money problems.

Can you make each column and row add up to the correct amount?

Place 1p, 2p and 5p coins into the empty boxes to help you solve the problem.

	9p	9p	7p	12p
9p	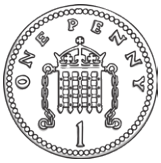	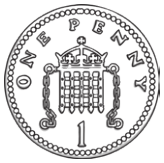		
6p			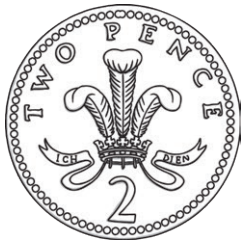	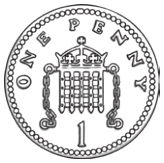
14p	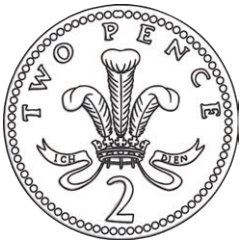	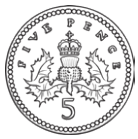		
8p		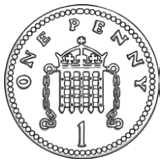		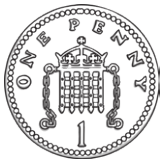

Draw the missing coins when you have found the solution.

Missing Money **Answers**

Can you make each column and row add up to the correct amount?

Place 1p, 2p and 5p coins into the empty boxes to help you solve the problem.

	9p	**9p**	**7p**	**12p**
9p	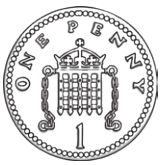	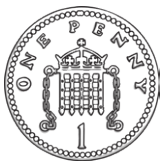	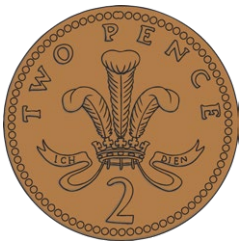	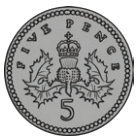
6p	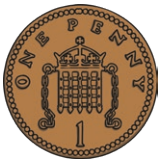	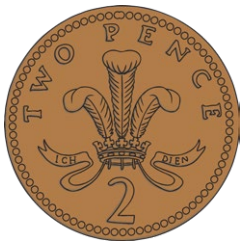	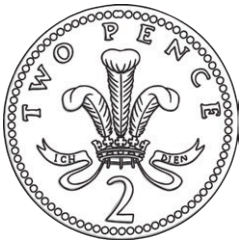	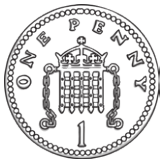
14p	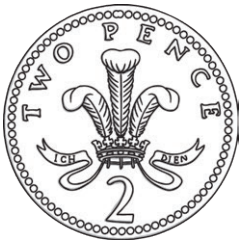	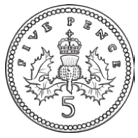	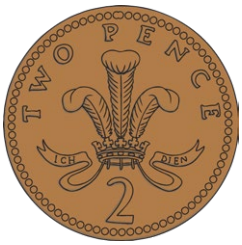	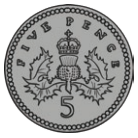
8p	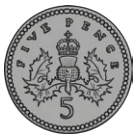	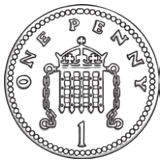	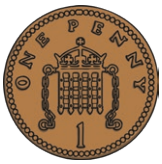	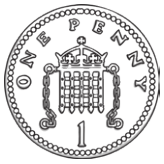

Draw the missing coins when you have found the solution.

Missing Money

To solve missing money problems.

Can you make each column and row add up to the correct amount?

Place 1p, 2p, 5p, 10p and 20p coins into the empty boxes to help you solve the problem.

	13p	21p	23p	37p
15p		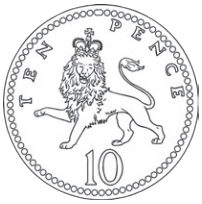		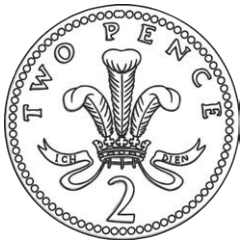
13p			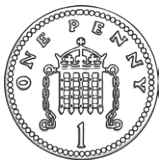	
26p		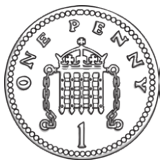	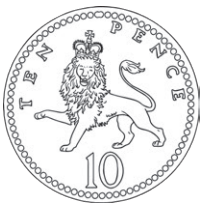	
40p	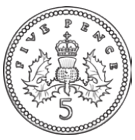	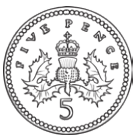		

Draw the missing coins when you have found the solution.

Missing Money

Challenge

Can you make your own missing money problem for a partner to solve?

Missing Money **Answers**

Can you make each column and row add up to the correct amount?

Place 1p, 2p, 5p, 10p and 20p coins into the empty boxes to help you solve the problem.

	13p	**21p**	**23p**	**37p**
15p	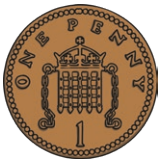	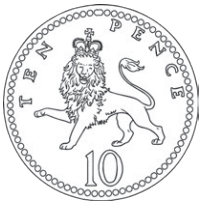	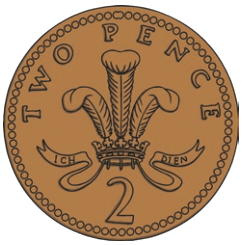	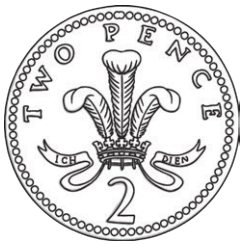
13p	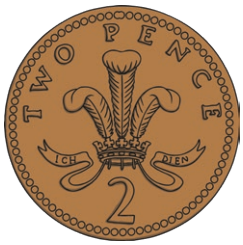	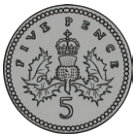	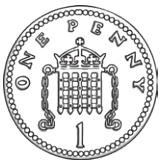	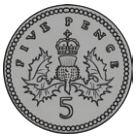
26p	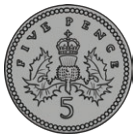	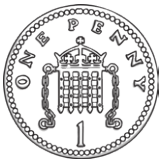	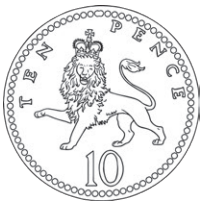	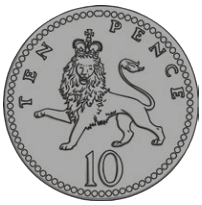
40p	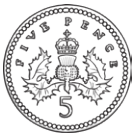	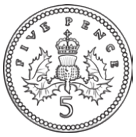	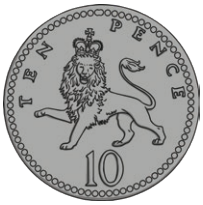	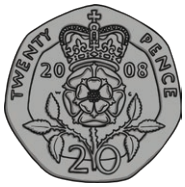

Draw the missing coins when you have found the solution.