Minutes to the Hour

I can tell and write the time in minutes to the hour.

1) Use a ruler to draw the hands on the clock faces to show these times:

a)

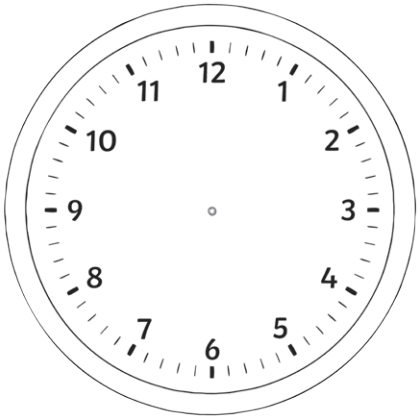

23 minutes to 6

b)

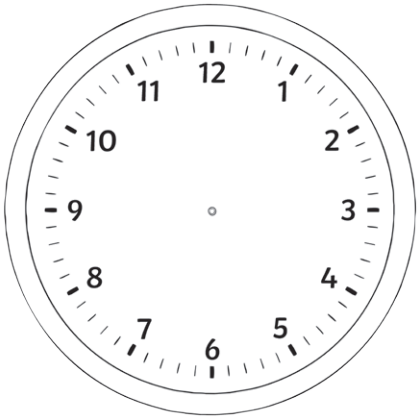

8 minutes to 3

c)

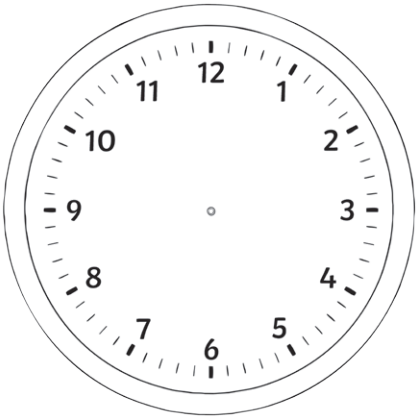

13 minutes to 4

d)

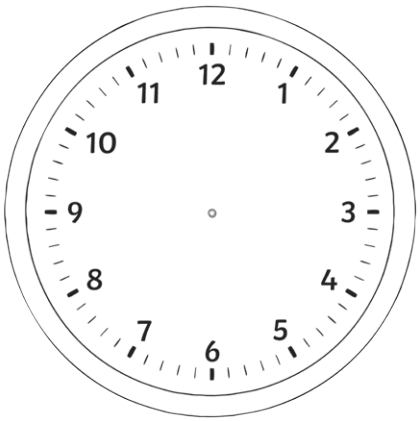

24 minutes to 10

2) Underneath each clock, write the time shown:

a)

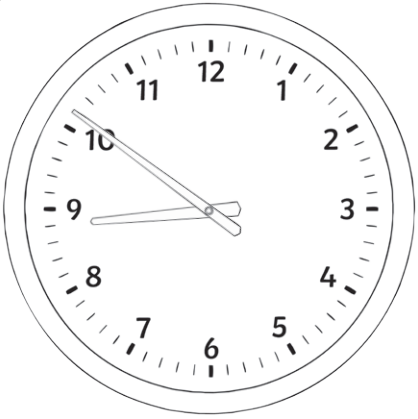

_____

b)

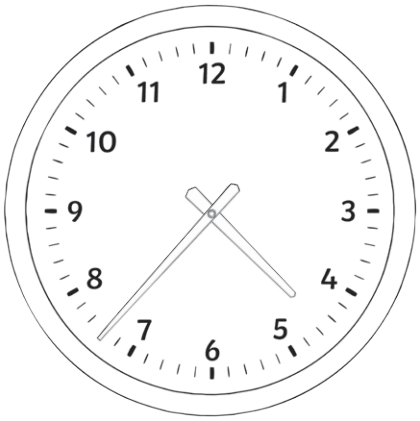

_____

c)

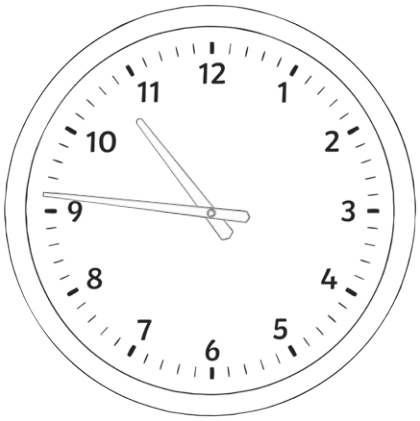

_____

d)

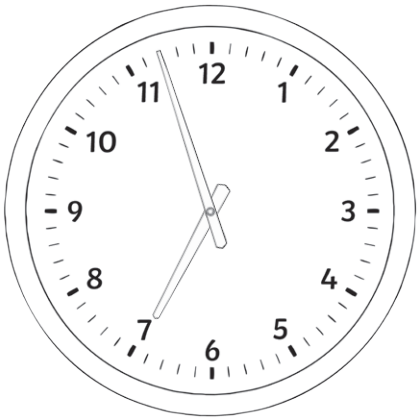

_____

3) Each of the clocks shown are 5 minutes slow. Write the correct time underneath.

a)

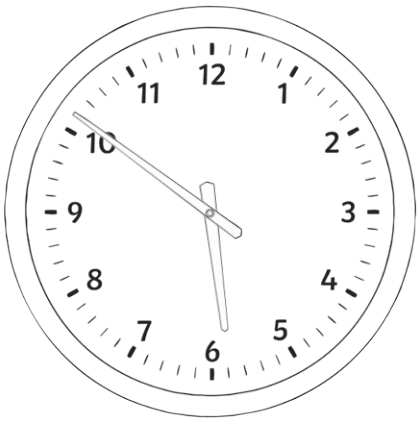

correct time: _____

b)

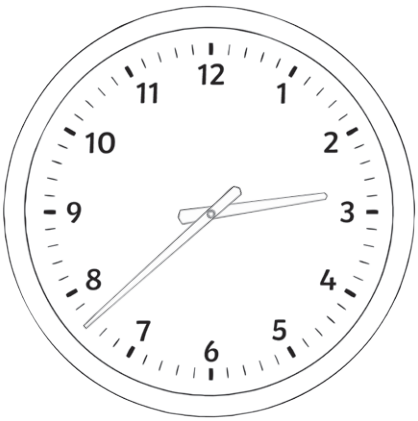

correct time: _____

4) Each of the clocks shown are 10 minutes fast. Write the correct time underneath.

a)

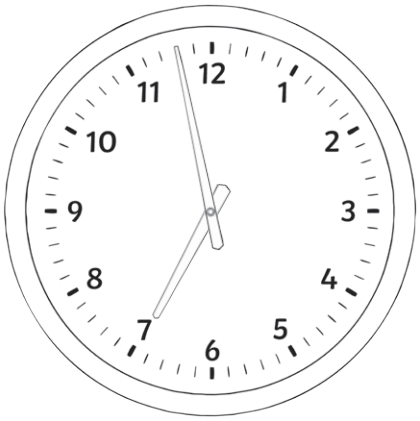

correct time: _____

b)

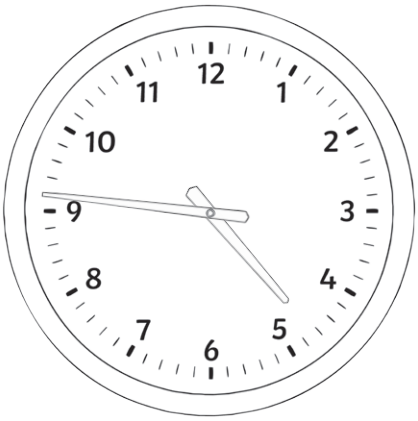

correct time: _____

Draw the time to answer the questions.

5)

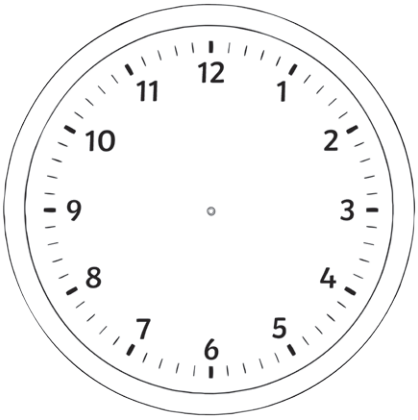

At 10 to 12, I set off to my friend's house. It takes me 9 minutes to walk there. What time do I get to my friend's house?

6)

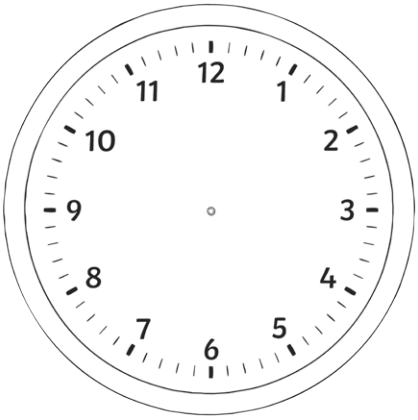

At 25 to 8, Spencer gets on a bus to take him into town. The journey lasts 22 minutes. What time does he get off the bus?

7)

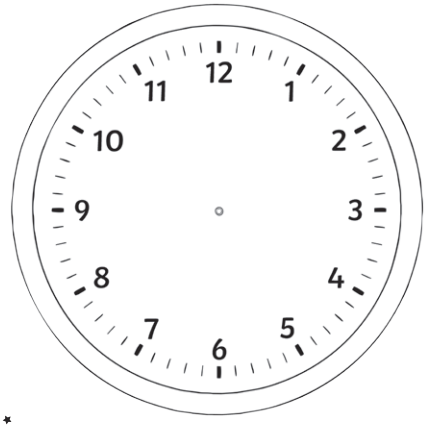

At 20 to 6, Keenan starts to do his homework. It takes him 16 minutes. What time does he finish his homework?

8)

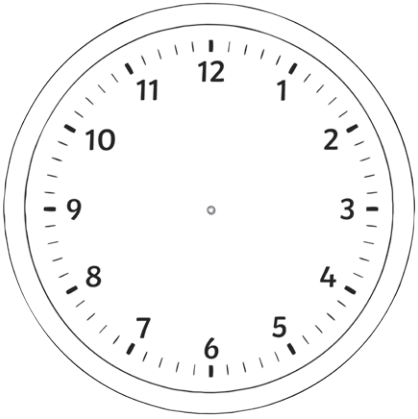

My dad picks me up from school at half past 3. He takes me to visit my grandparents. We travel for 19 minutes in the car. What time do we arrive there?

Minutes to the Hour **Answers**

Question	Answer	
1.	Use a ruler to draw hands on the clock faces to show these times.	
a.	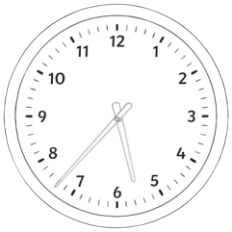	b. 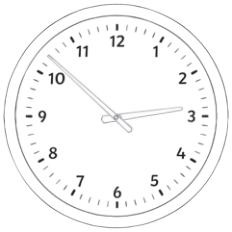
c.	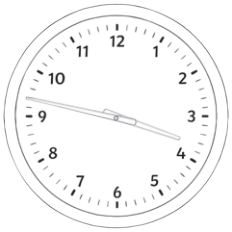	d. 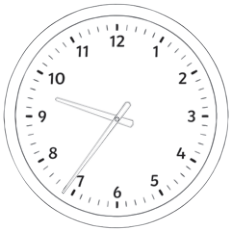
2.	Underneath each clock, write the time shown:	
a.	*9 minutes to 9*	
b.	*23 minutes to 5*	
c.	*14 minutes to 11*	
d.	*3 minutes to 7*	
3.	Each of the clocks shown are 5 minutes slow. Write the correct time underneath.	
a.	*4 minutes to 6*	
b.	*17 minutes to 3*	
4.	Each of the clocks shown are 10 minutes fast. Write the correct time underneath.	
a.	*12 minutes to 7*	
b.	*24 minutes to 5*	

Minutes to the Hour **Answers**

Question	Answer
5.	At 10 to 12, I set off to my friend's house. It takes me 9 minutes to walk there. What time do I get to my friend's house?
	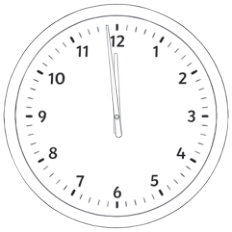
6.	At 25 to 8, Spencer gets on a bus to take him into town. The journey lasts 22 minutes. What time does he get off the bus?
	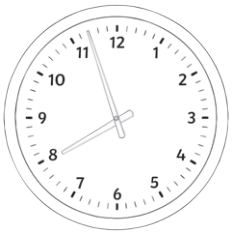
7.	At 20 to 6, Keenan starts to do his homework. It takes him 16 minutes. What time does he finish his homework?
	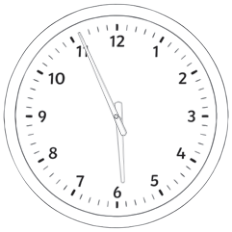
8.	My dad picks me up from school at half past 3. He takes me to visit my grandparents. We travel for 19 minutes in the car. What time do we arrive there?
	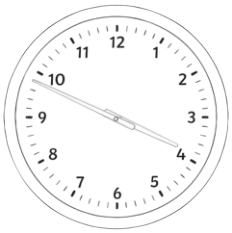