Minutes to the Hour

I can tell and write the time in minutes to the hour.

1) On each clock, the hour hand has been drawn.
Draw the minute hand to complete each clock.

a)

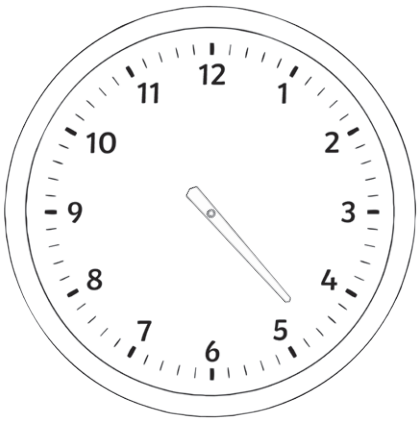

17 minutes to 5

b)

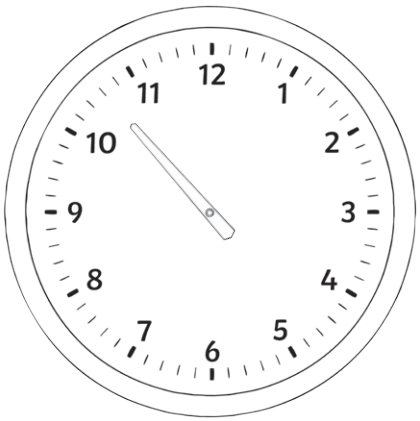

21 minutes to 11

c)

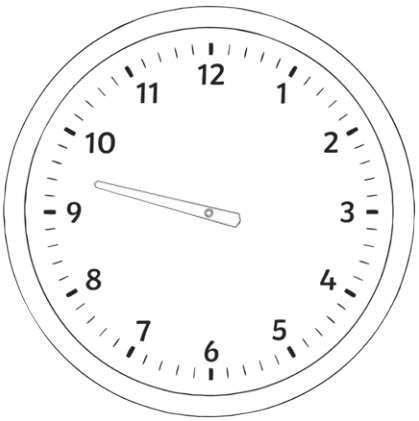

27 minutes to 10

d)

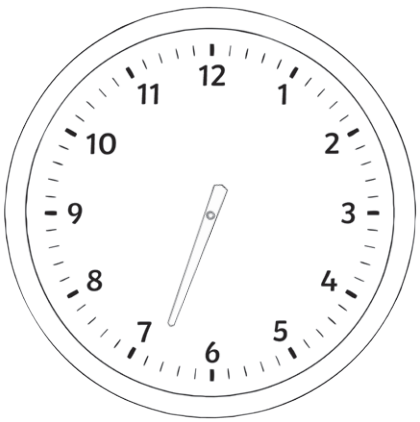

16 minutes to 7

2) Use a ruler to draw both hands on the clock faces to show these times:

a)

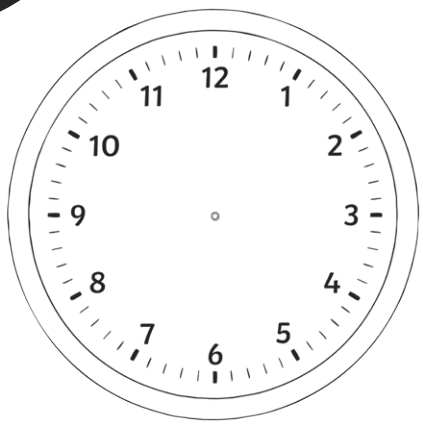

17 minutes to 7

b)

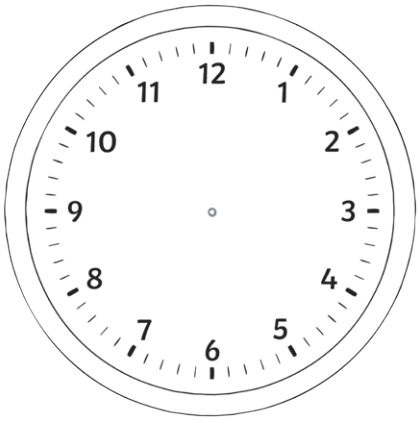

24 minutes to 3

c)

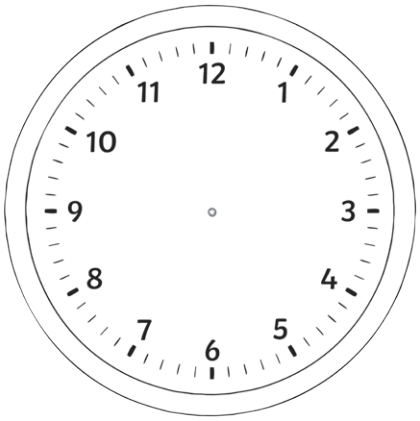

22 minutes to 4

d)

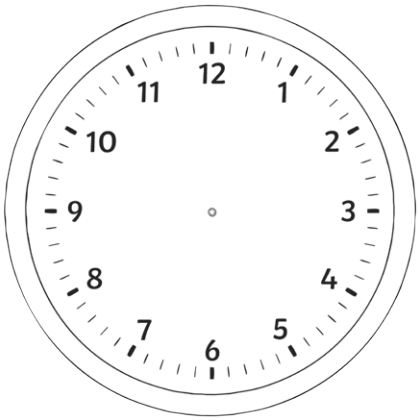

13 minutes to 7

3) Underneath each clock, write the time shown.

a)

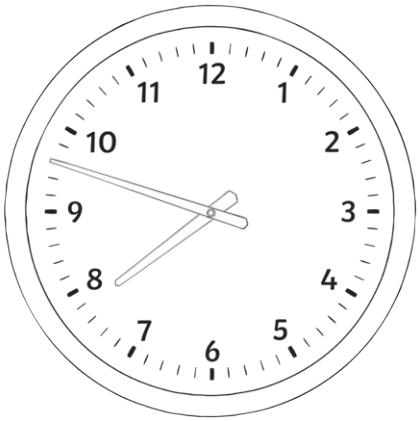

_____

b)

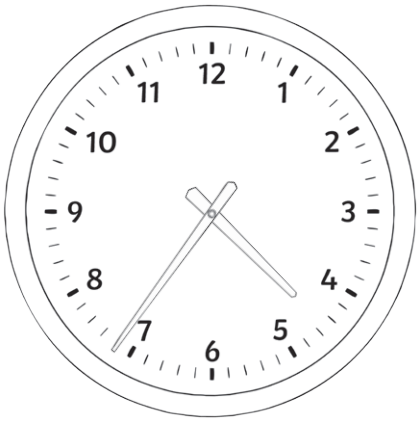

_____

c)

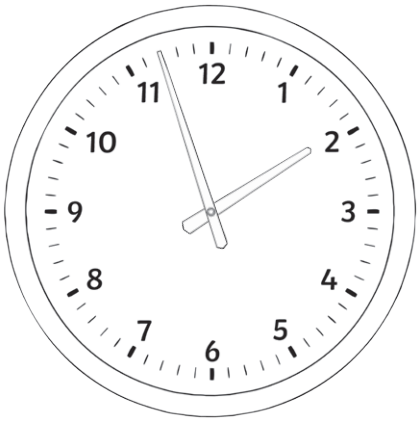

_____

Minutes to the Hour **Answers**

Question	Answer	
1.	On each clock, the hour hand has been drawn. Draw the minute hand to complete each clock.	
a. 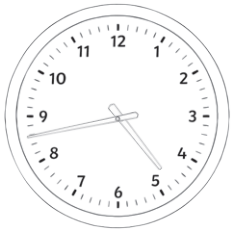		b. 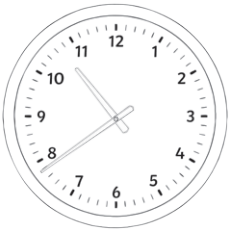
c. 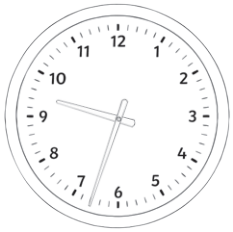		d. 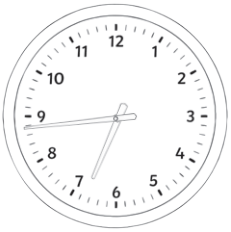
2.	Use a ruler to draw both hands on the clock faces to show these times:	
a. 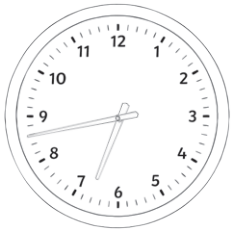		b. 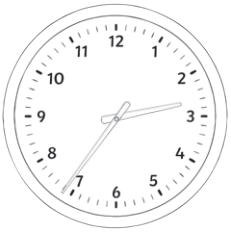
c. 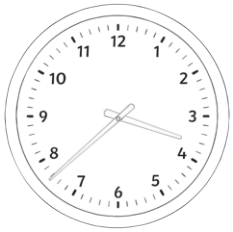		d. 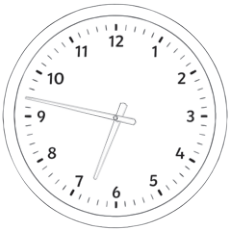
3.	Underneath each clock, write the time shown.	
a.	***12 minutes to 8***	
b.	***24 minutes to 5***	
c.	***3 minutes to 2***	