Telling the Time in Five-Minute Intervals

I can tell and write the time in 5-minute intervals.

1) Write the time shown underneath each clock. Use this labelled clock to help.

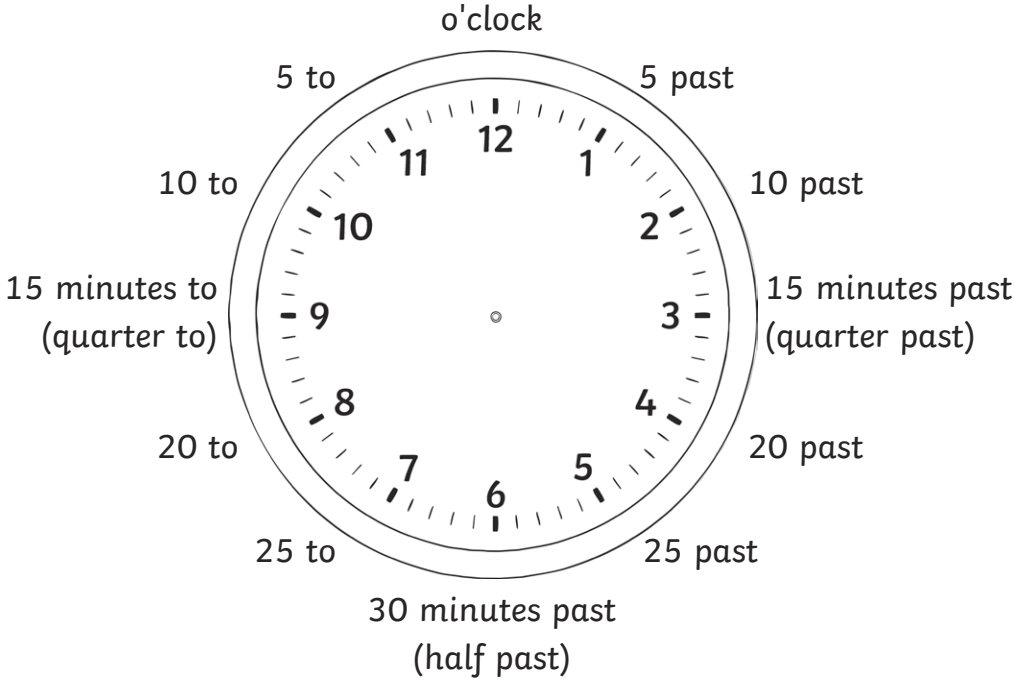

a)

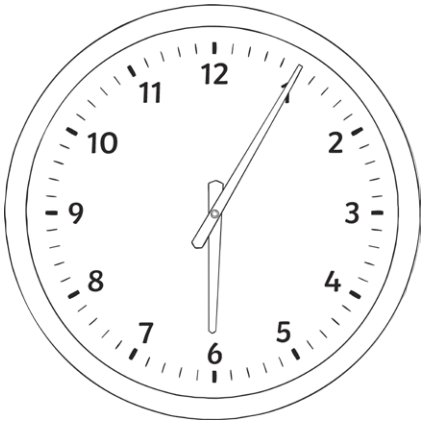

b)

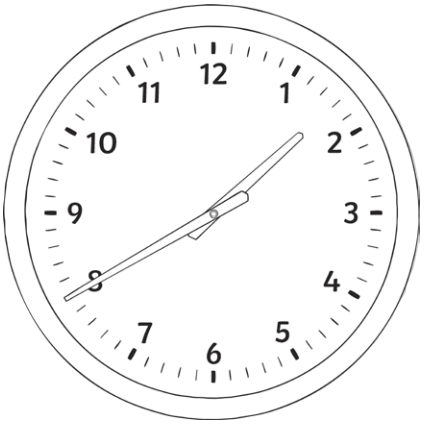

c)

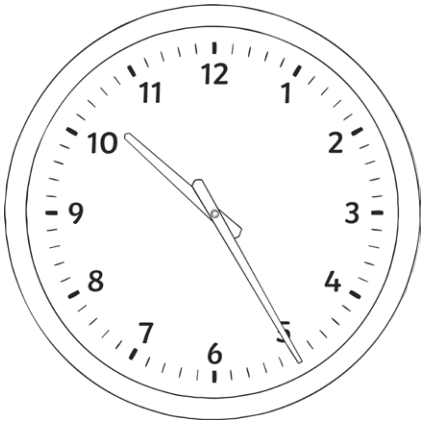

d)

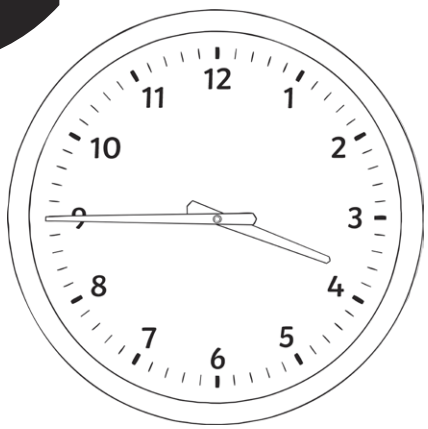

e)

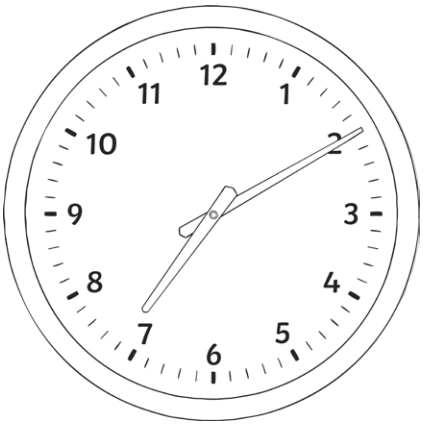

f)

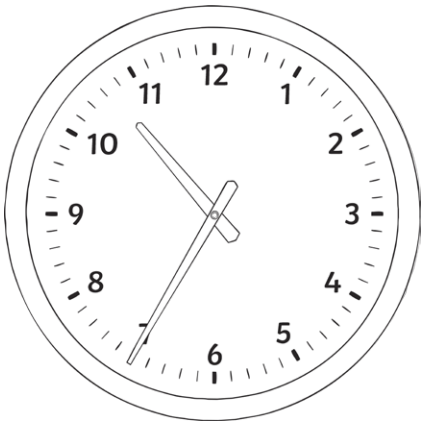

g)

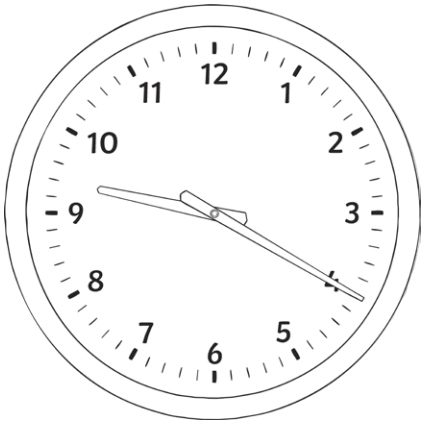

2) Draw hands on each clock to show the time.

a)

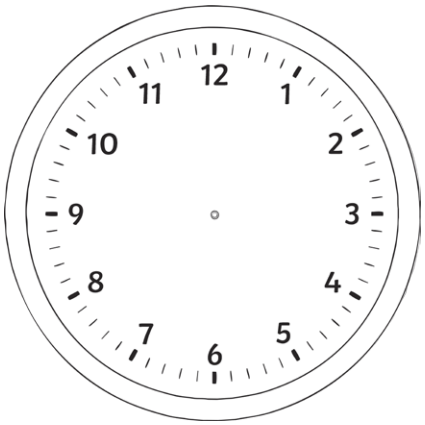

quarter to 6

b)

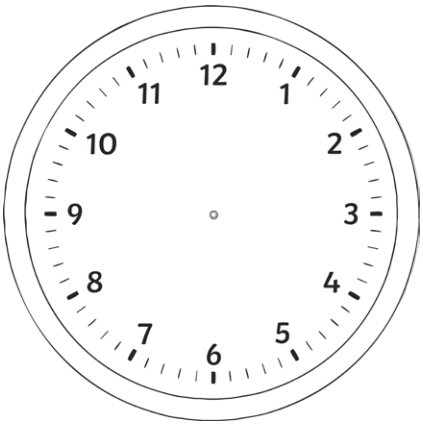

5 to 9

c)

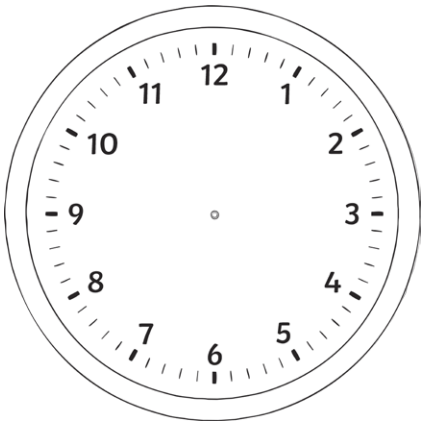

20 past 11

d)

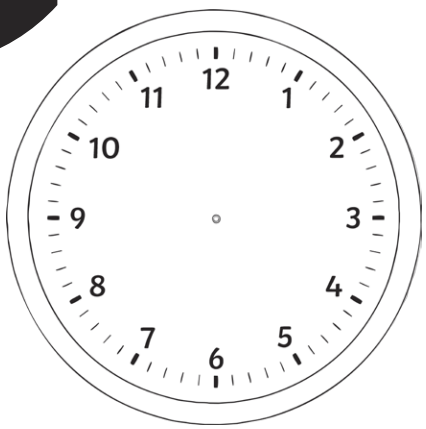

10 to 5

e)

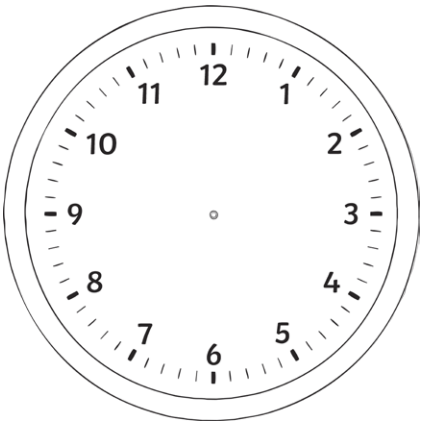

25 past 12

Telling the Time in Five-Minute Intervals **Answers**

Question	Answer
1.	Write the time shown underneath each clock.
a.	*5 past 6*
b.	*20 to 2*
c.	*25 past 10*
d.	*quarter to 4*
e.	*10 past 7*
f.	*25 to 11*
g.	*20 past 9*
2.	Draw hands on each clock to show the time.

a.

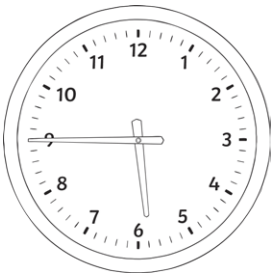

b.

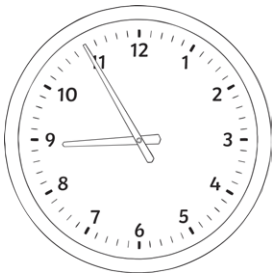

c.

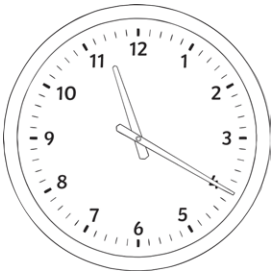

d.

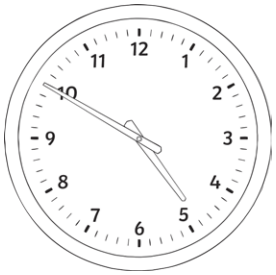

e.

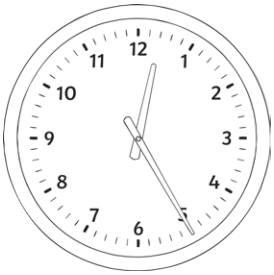