# Minutes Past the Hour

I can tell and write the time in minutes past the hour.

1) Underneath each clock, write the time shown.

a)

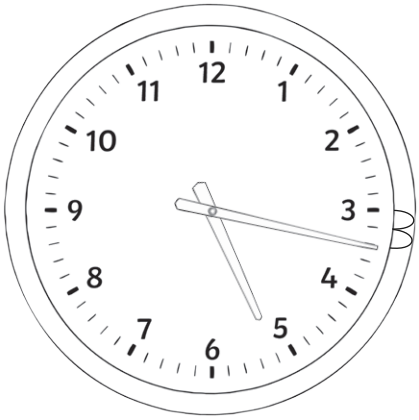

b)

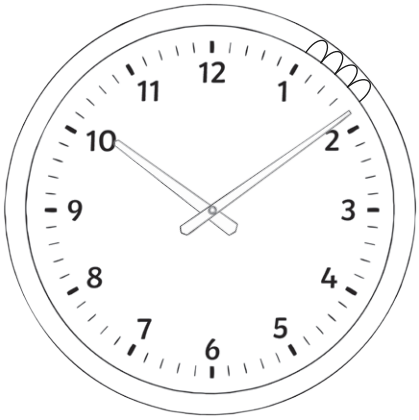

c)

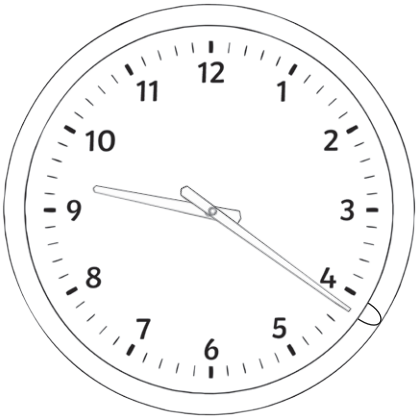

d)

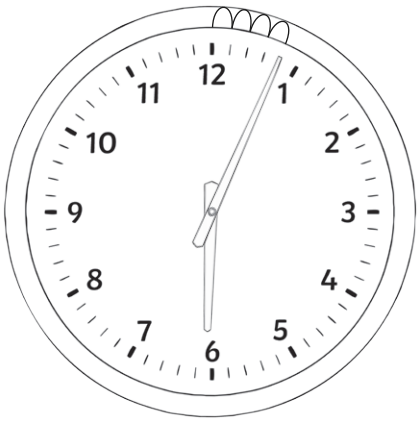

e)

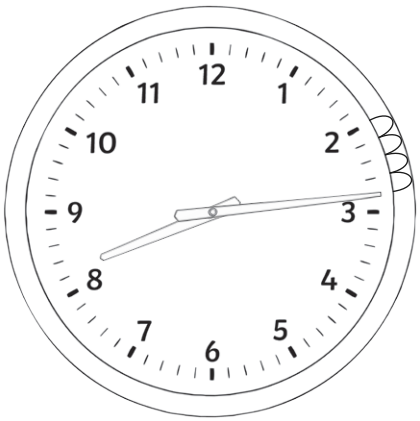

f)

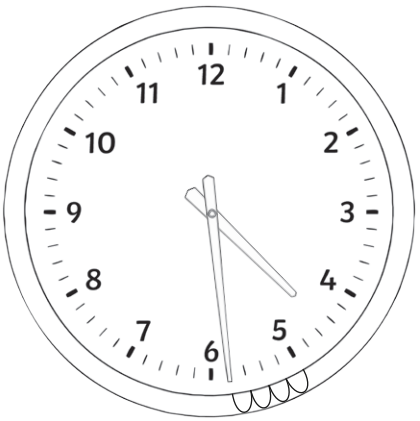

g)

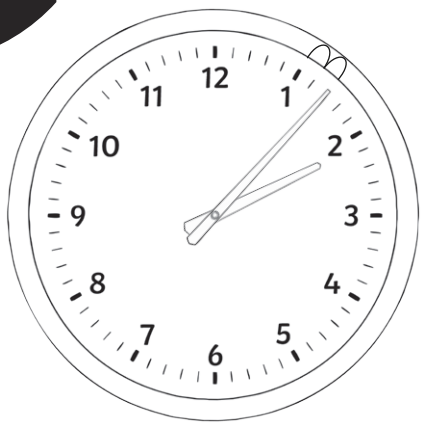

h)

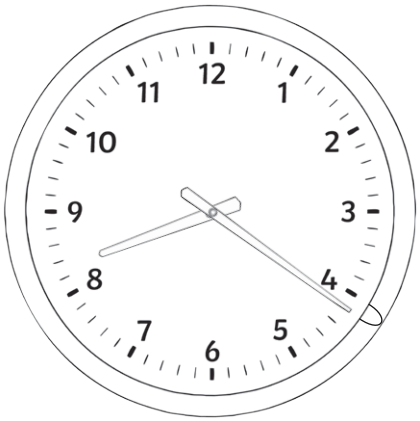

2) Use a ruler to draw hands on the clock faces to show these times:

a)

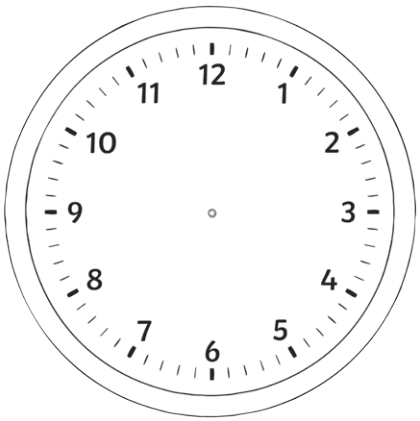

17 minutes past 7

b)

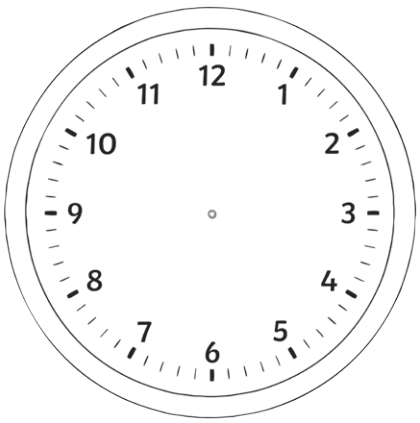

24 minutes past 3

c)

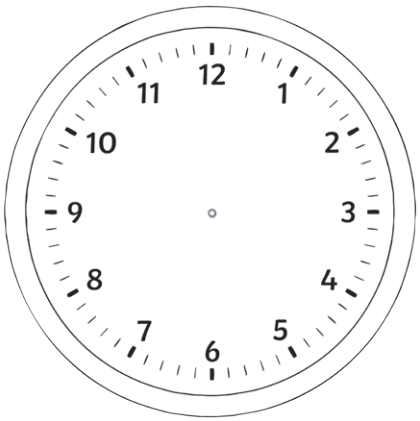

22 minutes past 9

d)

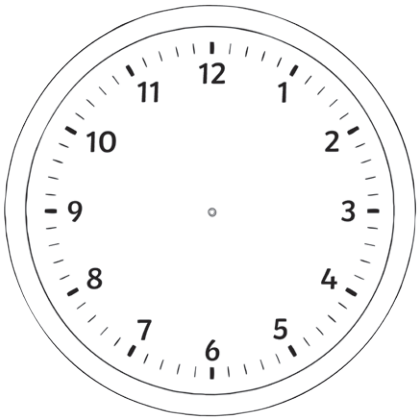

13 minutes past 7

# Minutes Past the Hour **Answers**

| Question | Answer |
|---|---|
| **1.** | Underneath each clock, write the time shown. |
| a. | 17 minutes past 5 |
| b. | 9 minutes past 10 |
| c. | 21 minutes past 9 |
| d. | 4 minutes past 6 |
| e. | 14 minutes past 8 |
| f. | 29 minutes past 4 |
| g. | 7 minutes past 2 |
| h. | 21 minutes past 8 |
| **2.** | Use a ruler to draw hands on the clock faces to show these times: |

a.

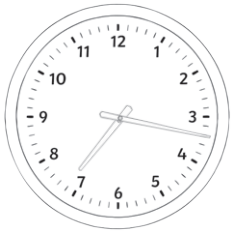

b.

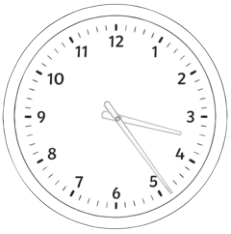

c.

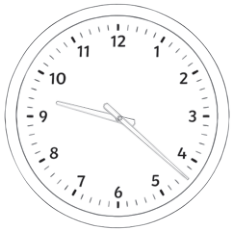

d.

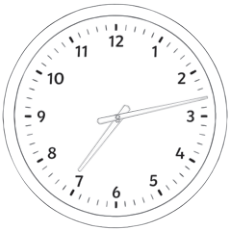