Minutes Past the Hour

I can tell and write the time in minutes past the hour.

1) Underneath each clock, write the time shown.

a)

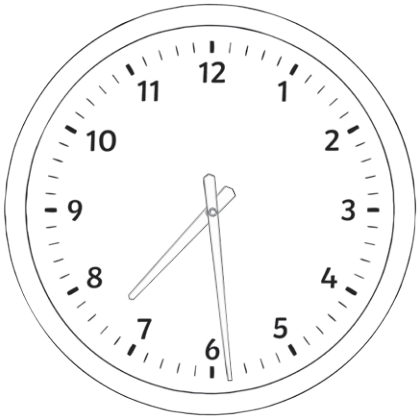

b)

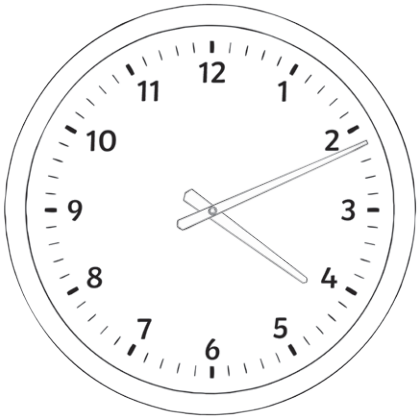

c)

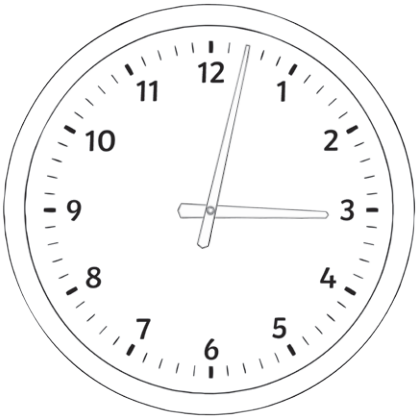

d)

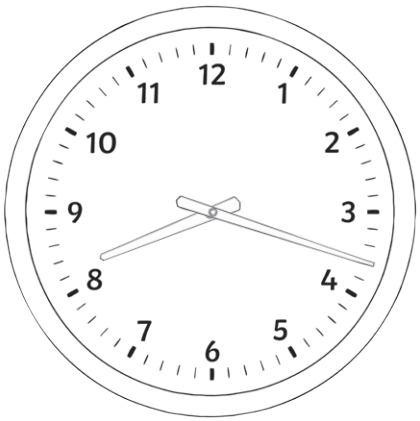

e)

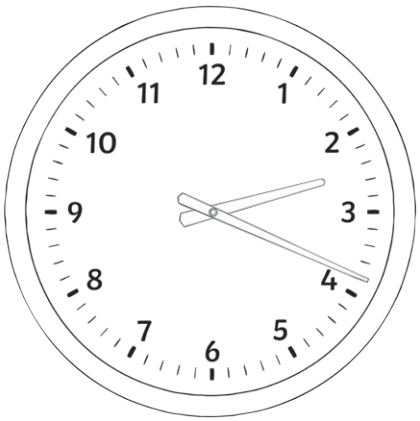

f)

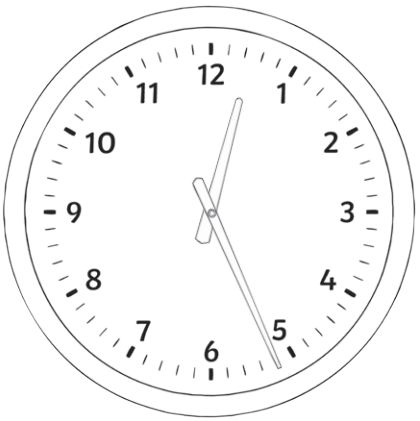

g)

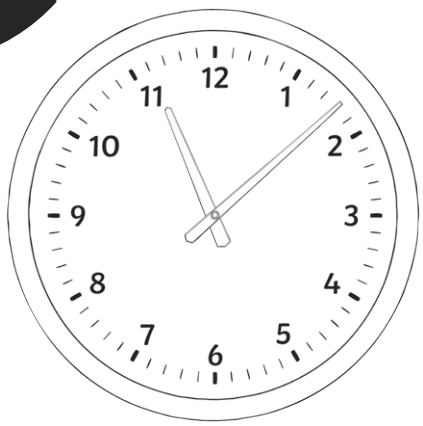

h)

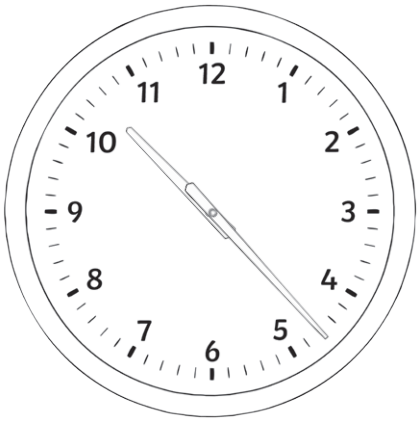

2) Use a ruler to draw hands on the clock faces to show these times:

a)

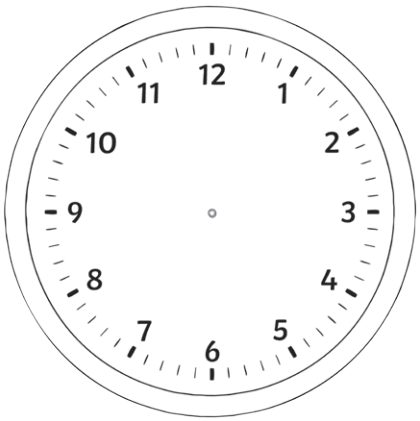

24 minutes past 4

b)

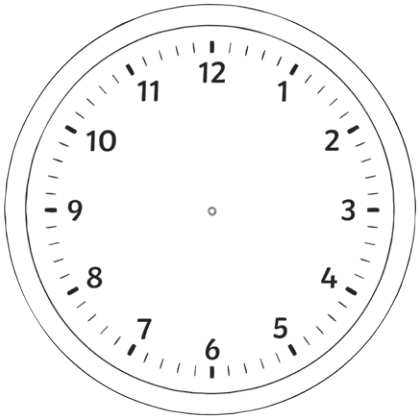

13 minutes past 8

c)

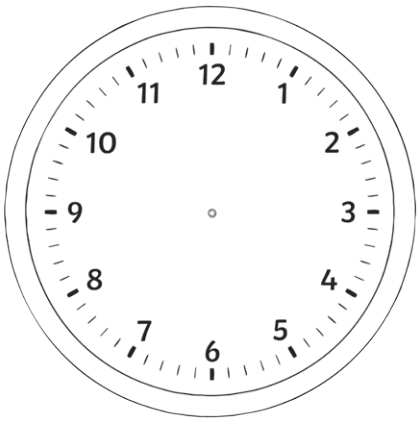

11 minutes past 7

d)

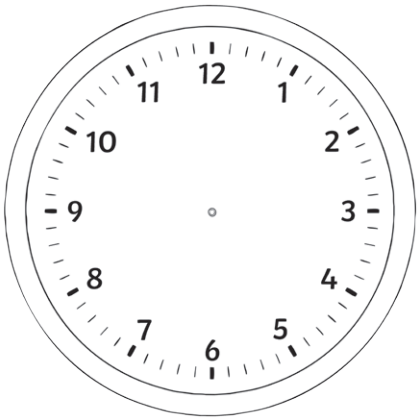

7 minutes past 9

Minutes Past the Hour **Answers**

Question	Answer
1.	Underneath each clock, write the time shown.
a.	29 minutes past 7
b.	11 minutes past 4
c.	2 minutes past 3
d.	18 minutes past 8
e.	19 minutes past 2
f.	26 minutes past 12
g.	8 minutes past 11
h.	23 minutes past 10
2.	Use a ruler to draw hands on the clock faces to show these times:

a.

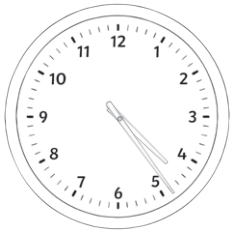

b.

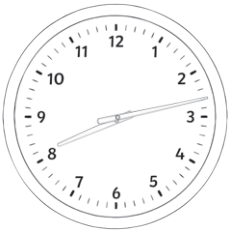

c.

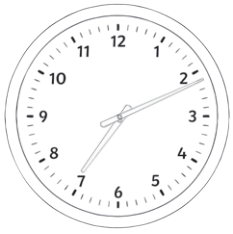

d.

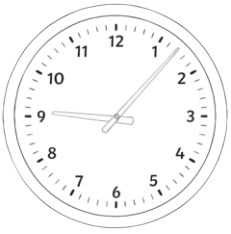