HOW LONG IS A SHADOW?

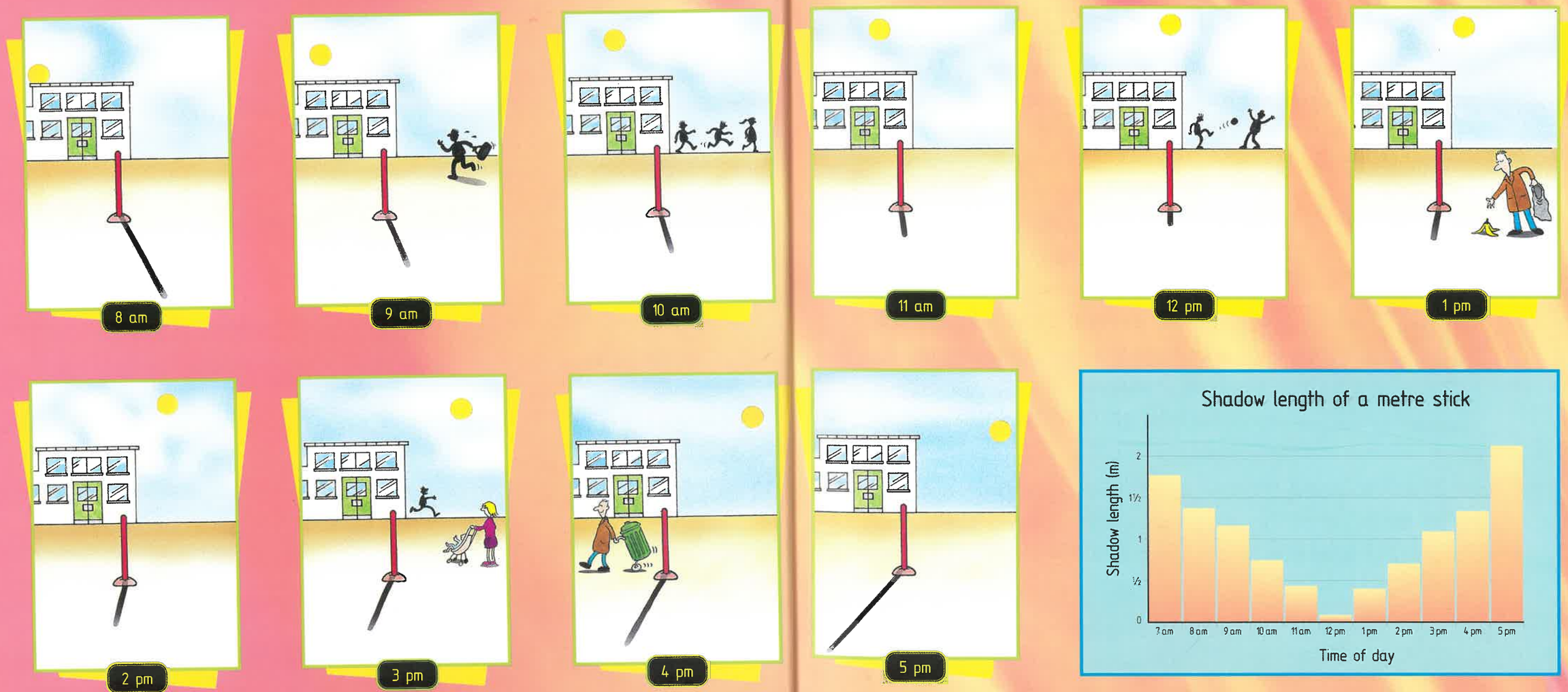

A Year 3 class placed a metre stick in a lump of clay on their school playground. Every hour they measured the length of the shadow. They made their results into a graph.