Five-Minute Digital Times

I can tell the time in 5-minute intervals using a digital clock.

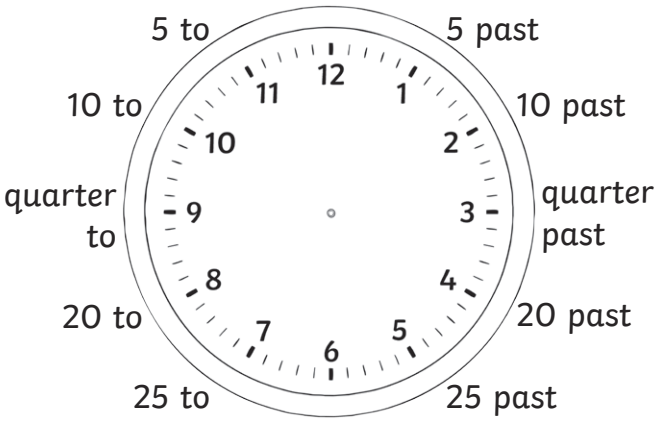

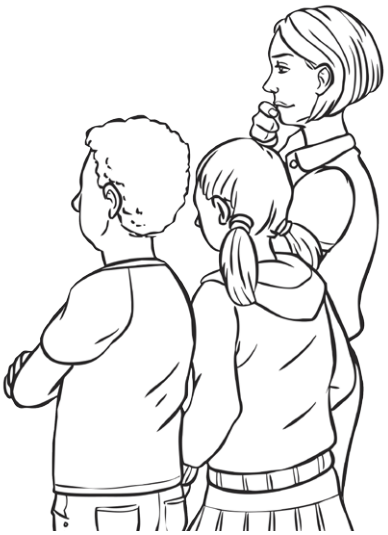

1) Write the time in words under the digital clocks.

a)

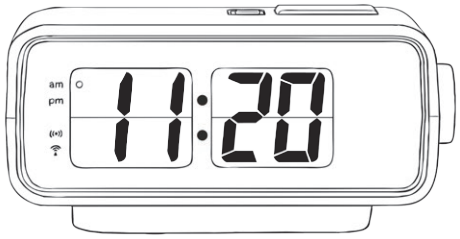

_____

b)

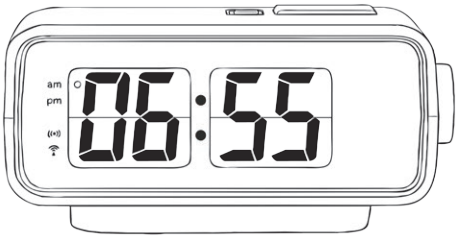

_____

c)

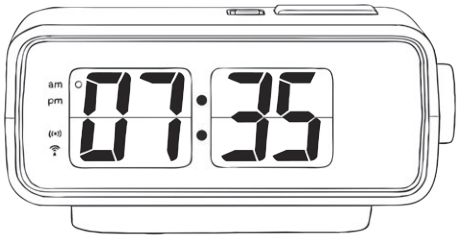

_____

d)

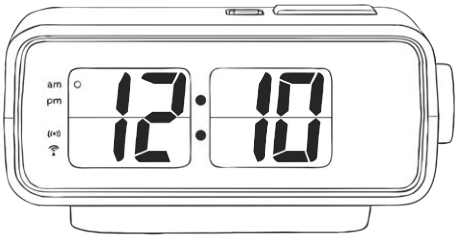

_____

e)

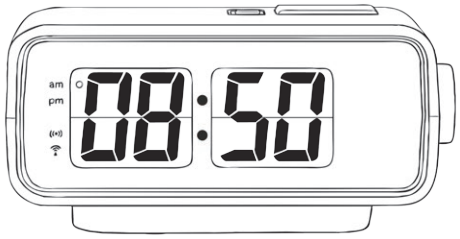

_____

f)

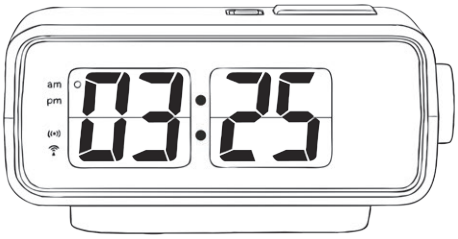

_____

g)

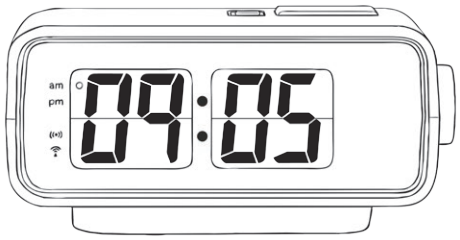

h)

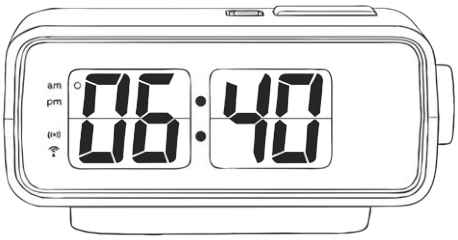

i)

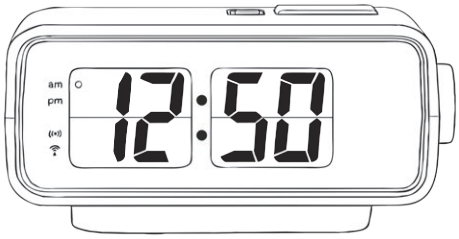

j)

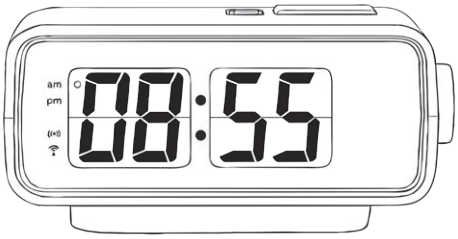

k)

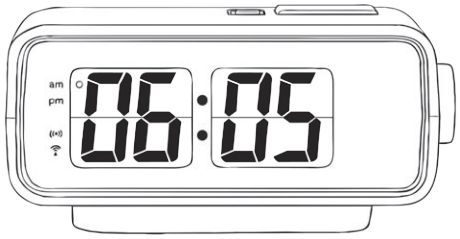

l)

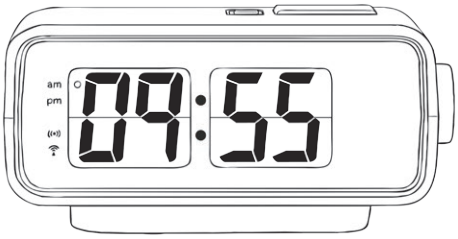

2) Draw hands on the clock to show these digital times, and write the time in words underneath.

a)

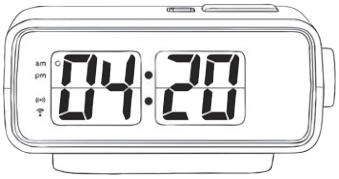

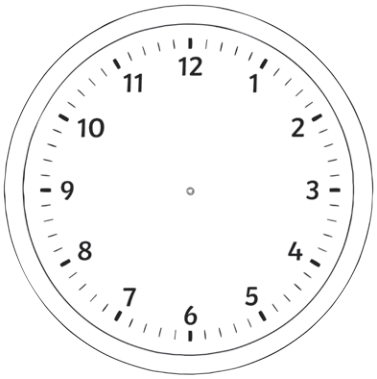

b)

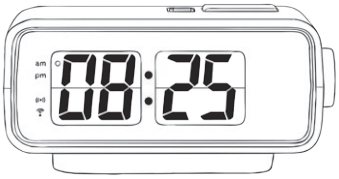

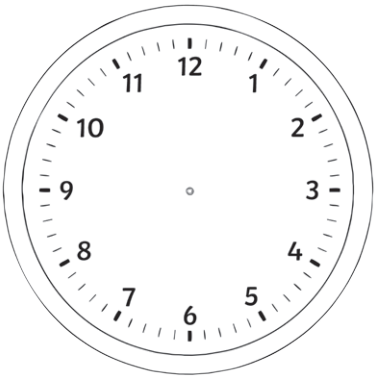

c)

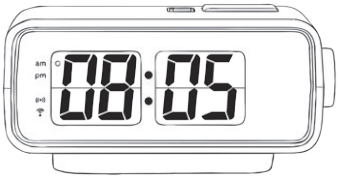

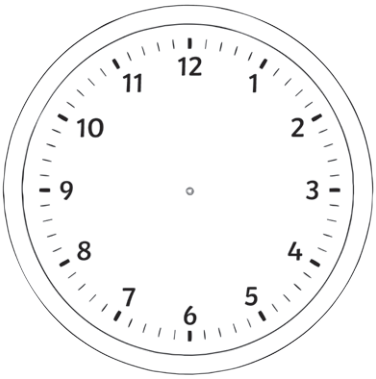

d)

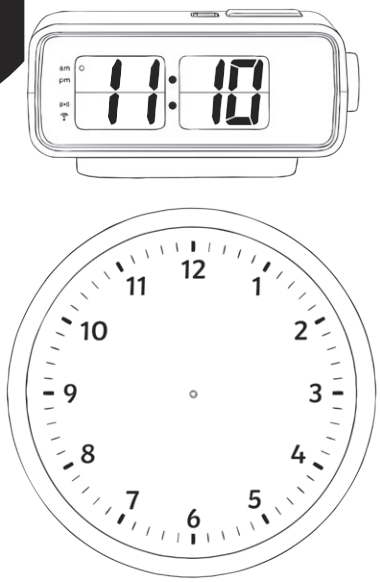

e)

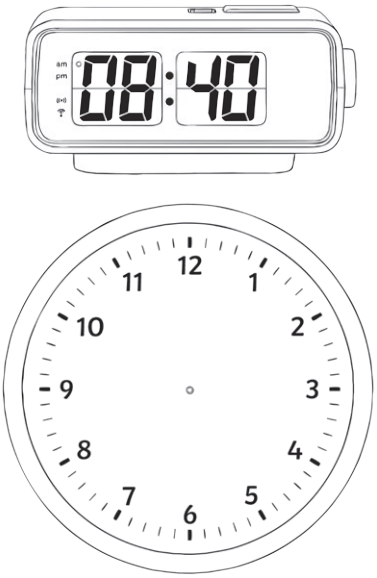

f)

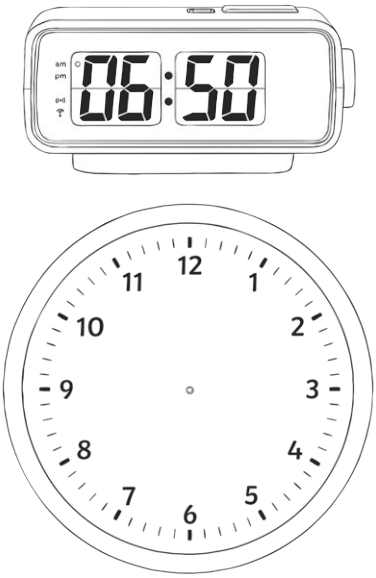

g)

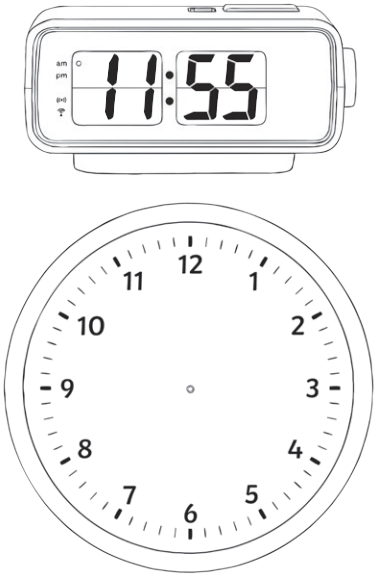

h)

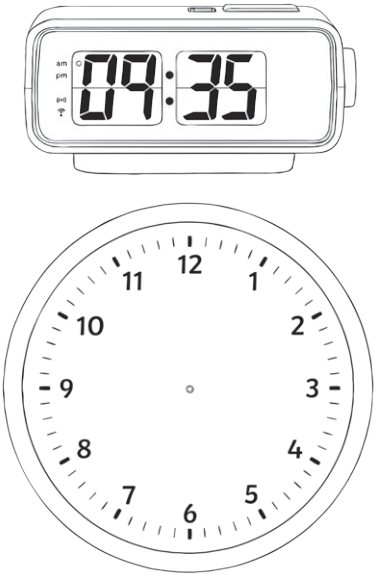

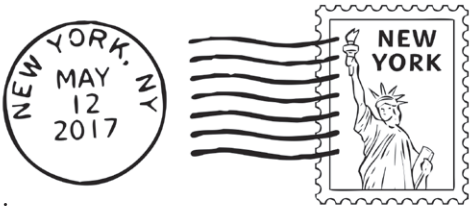

Here is a letter Gian wrote to a friend, explaining what he did on a day in the holidays. He wrote the times in numbers and words.

Hi Lee,
On Monday, I got up at 10 **past** 9 and had my breakfast. I watched TV until 10 **to** 10 and then I got ready to go out.
We caught the bus into town at 25 **past** 10 and we got off near the library at 25 **to** 11. The first shop we went to was a gaming shop. I was there until 20 **past** 11. We wandered in and out of lots of shops and at 5 **past** 12, we went to have something to eat. At 5 **to** 1, we hit the shops again, catching the bus back home at **quarter past** 3. As soon as I got home, I went to my room and played on my new game until we had our tea at 20 **to** 6. I spent the evening watching TV. At 10 **to** 9, my mum told me to get ready for bed and I finally went to sleep at 25 **to** 10.
What did you get up to?
Gian

3) Rewrite the letter, converting the analogue times into digital times.

Hi Lee,
On Monday, I got up at _____
and had my breakfast. I watched TV until
_____ and then I got ready to go out.
We caught the bus into town at _____ and we got off near the
library at _____ . The first shop we went to was a gaming shop. I
was there until _____ . We wandered in and out of lots of shops and
at _____ , we went to have something to eat. At _____ , we hit the
shops again, catching the bus back home at _____ . As soon as I got
home, I went to my room and played on my new game until we had our
tea at _____ . I spent the evening watching TV. At _____ , my mum
told me to get ready for bed and I finally went to sleep at _____ .
What did you get up to?
Gian

Five-Minute Digital Times **Answers**

Question	Answer
1. Write the time in words under the digital clocks.	
a.	20 past 11
b.	5 to 7
c.	25 to 8
d.	10 past 12
e.	10 to 9
f.	25 past 3
g.	5 past 9
h.	20 to 7
i.	10 to 1
j.	5 to 9
k.	5 past 6
l.	5 to 10

Question	Answer
2. Draw hands on the analogue clock so it shows the same time as the digital clock.	
a.	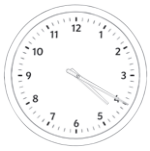 20 past 4
b.	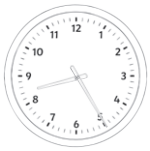 25 past 8
c.	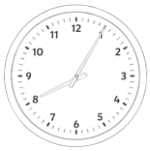 5 past 8
d.	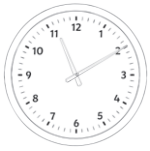 10 past 11
e.	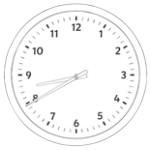 20 to 9
f.	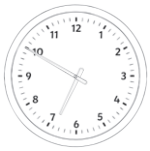 10 to 7
g.	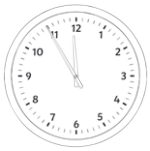 5 to 12
h.	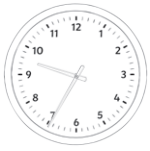 25 to 10

Five-Minute Digital Times **Answers**

Question	Answer
3. Rewrite the letter, converting the analogue times into digital times.	
	Hi Lee, On Monday, I got up at **9:10** and had my breakfast. I watched TV until **9:50** and then I got ready to go out. We caught the bus into town at **10:25** and we got off near the library at **10:35**. The first shop we went to was a gaming shop. I was there until **11:20**. We wandered in and out of lots of shops and at **12:05**, we went to have something to eat. At **12:55**, we hit the shops again, catching the bus back home at **3:15**. As soon as I got home, I went to my room and played on my new game until we had our tea at **5:40**. I spent the evening watching TV. At **8:50**, my mum told me to get ready for bed and I finally went to sleep at **9:35**. What did you get up to? Gian