Five-Minute Digital Times

I can tell the time in 5-minute intervals using a digital clock.

Past the Hour Times

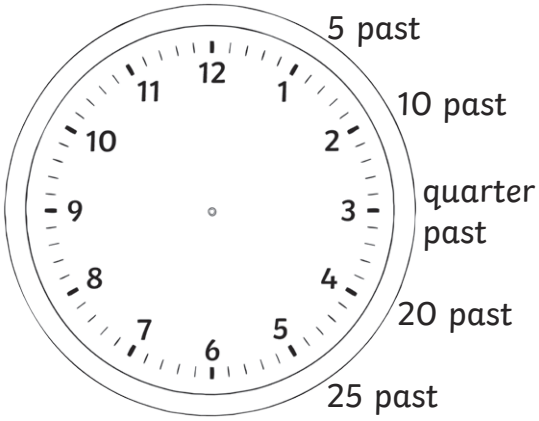

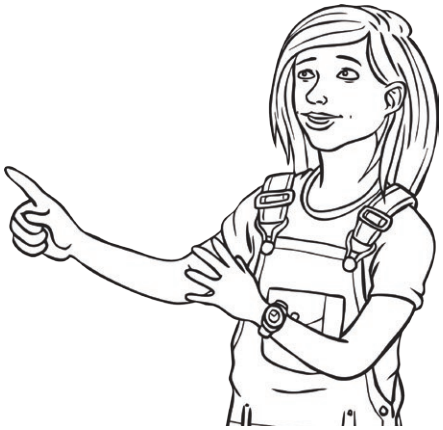

1) Write the time in words under the digital clocks. The first one has been done for you.

a)

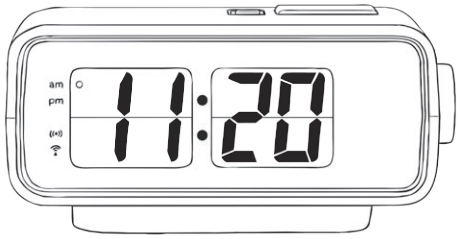

20 past 11

b)

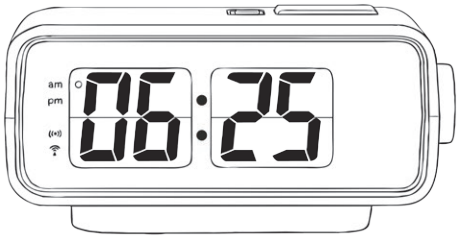

_____

c)

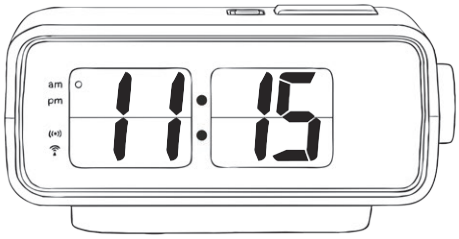

_____

d)

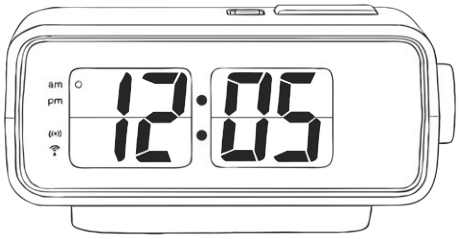

_____

e)

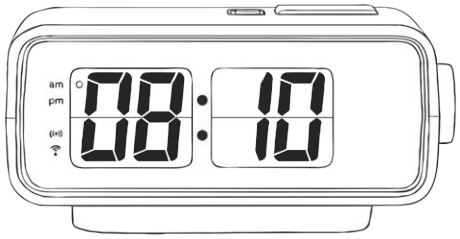

_____

f)

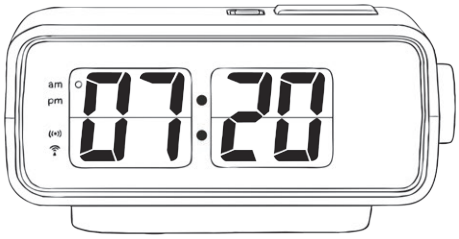

_____

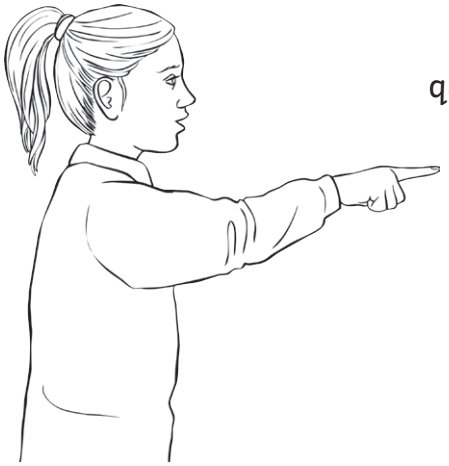

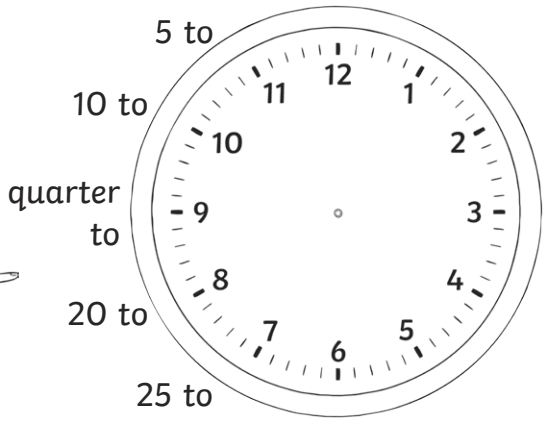

To the Hour Times

2) Write the time in words under the digital clocks.

a)

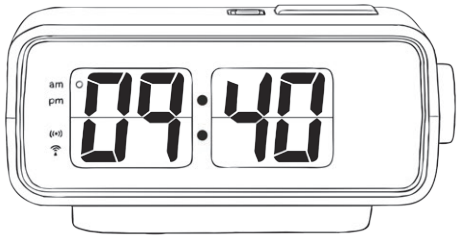

_____

b)

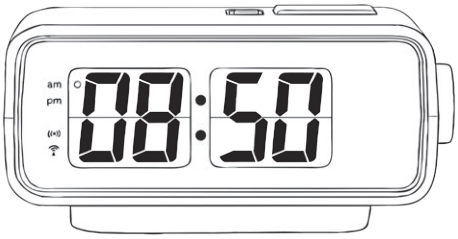

_____

c)

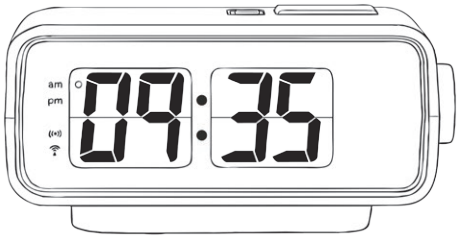

_____

d)

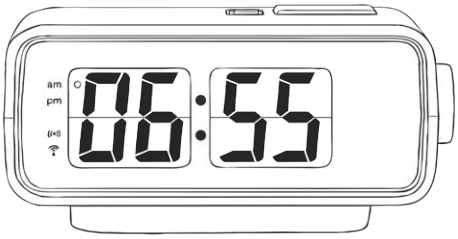

_____

e)

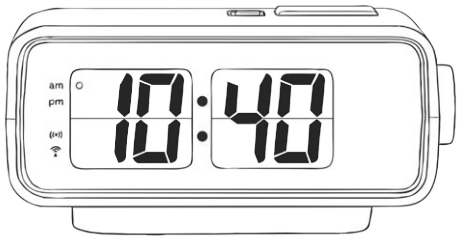

_____

f)

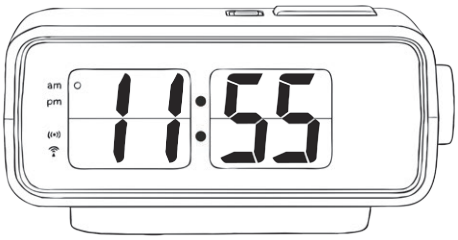

_____

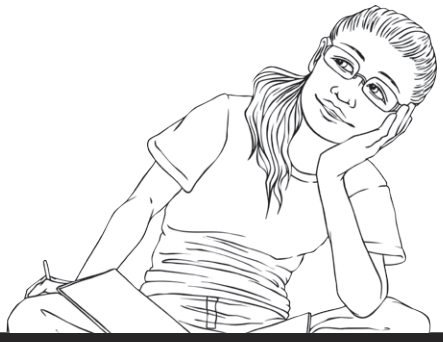

3) Draw hands on the analogue clock so it shows the same time as the digital clock.

a)

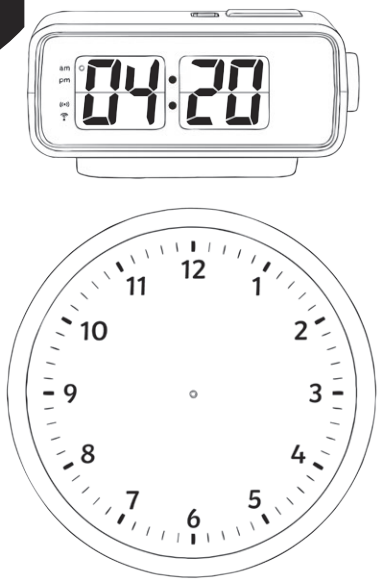

b)

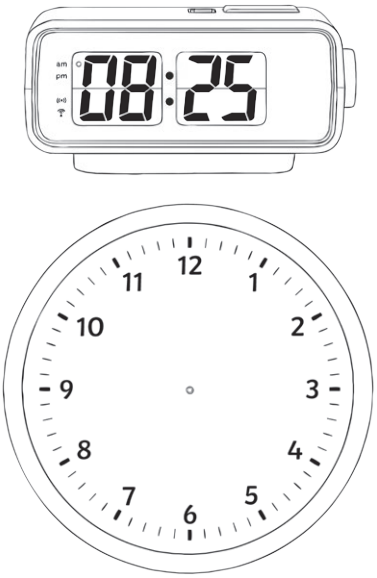

c)

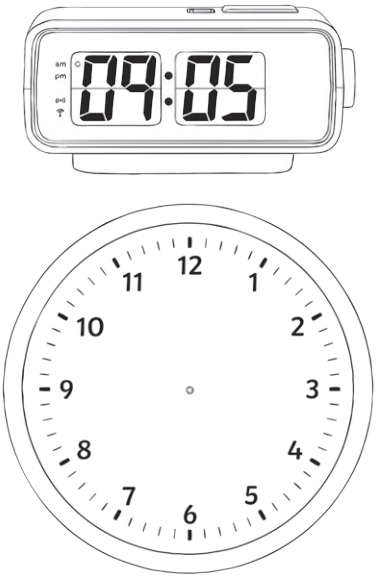

d)

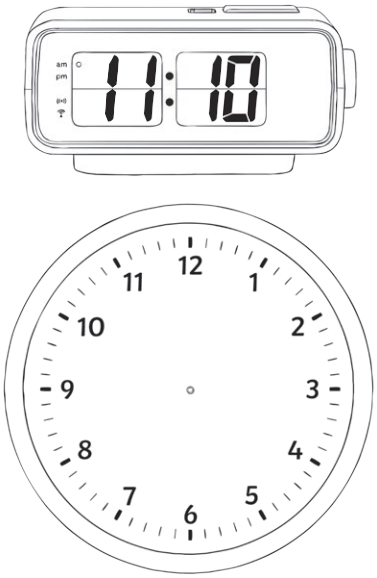

e)

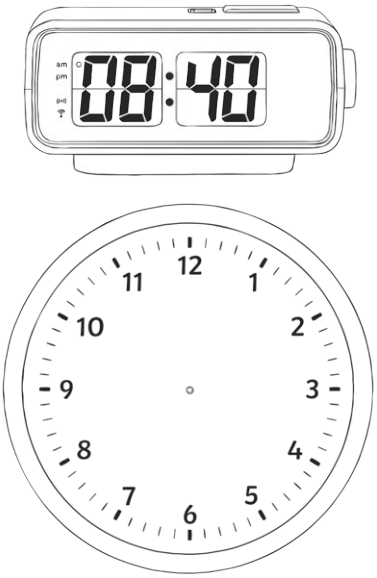

f)

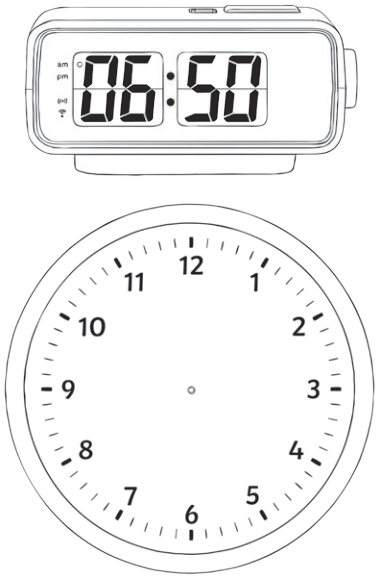

g)

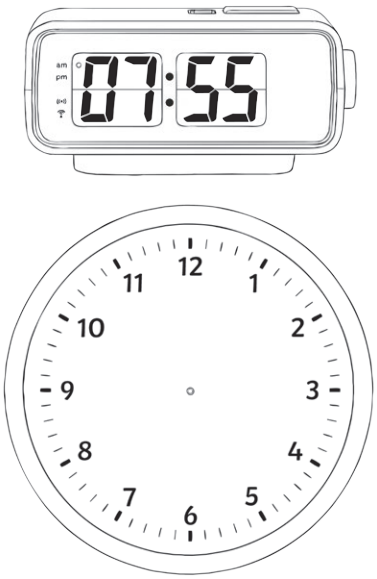

h)

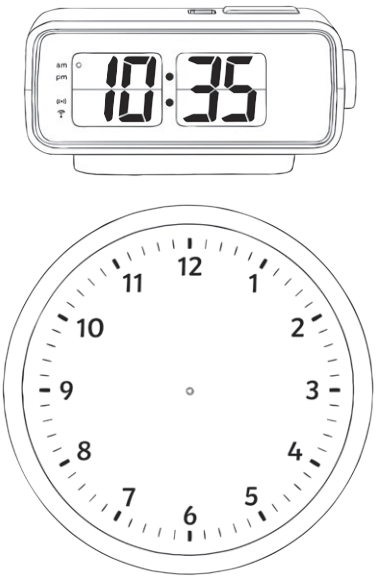

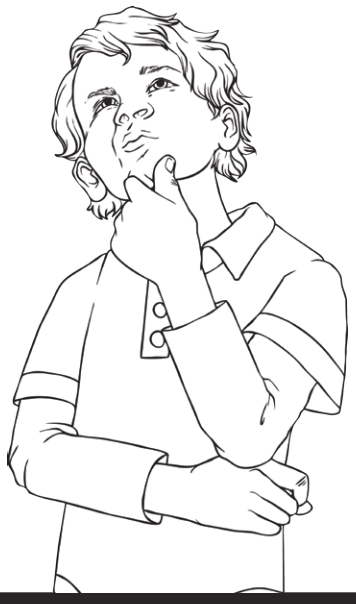

Five-Minute Digital Times **Answers**

Question	Answer
1. Write the time in words under the digital clocks.	
a.	20 past 11
b.	25 past 6
c.	quarter past 11
d.	5 past 12
e.	10 past 8
f.	20 past 7
2. Write the time in words under the digital clocks.	
a.	20 to 10
b.	10 to 9
c.	25 to 10
d.	5 to 7
e.	20 to 11
f.	5 to 12

Question	Answer
3. Draw hands on the analogue clock so it shows the same time as the digital clock.	
a.	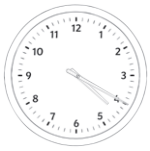 20 past 4
b.	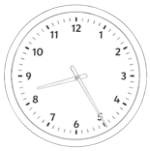 25 past 8
c.	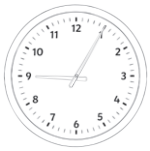 5 past 9
d.	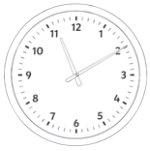 10 past 11
e.	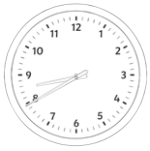 20 to 9
f.	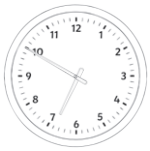 10 to 7
g.	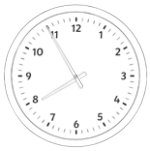 5 to 8
h.	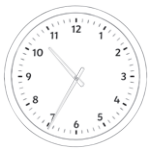 25 to 11